RUDENĖLIO

užduočių knygelė

Rimi

Sujunk taškus

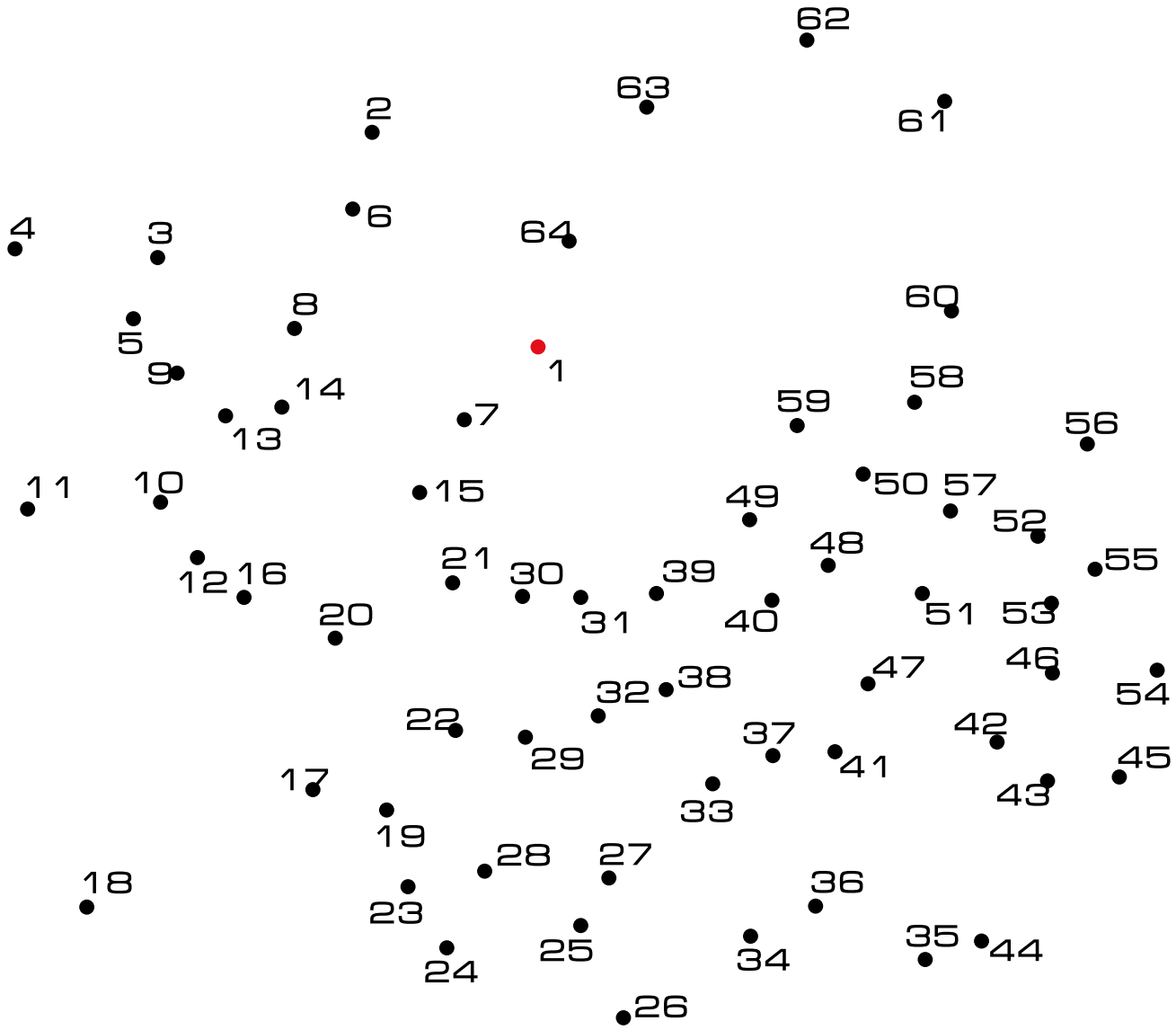

Kurių skaičių suma lygi 10?

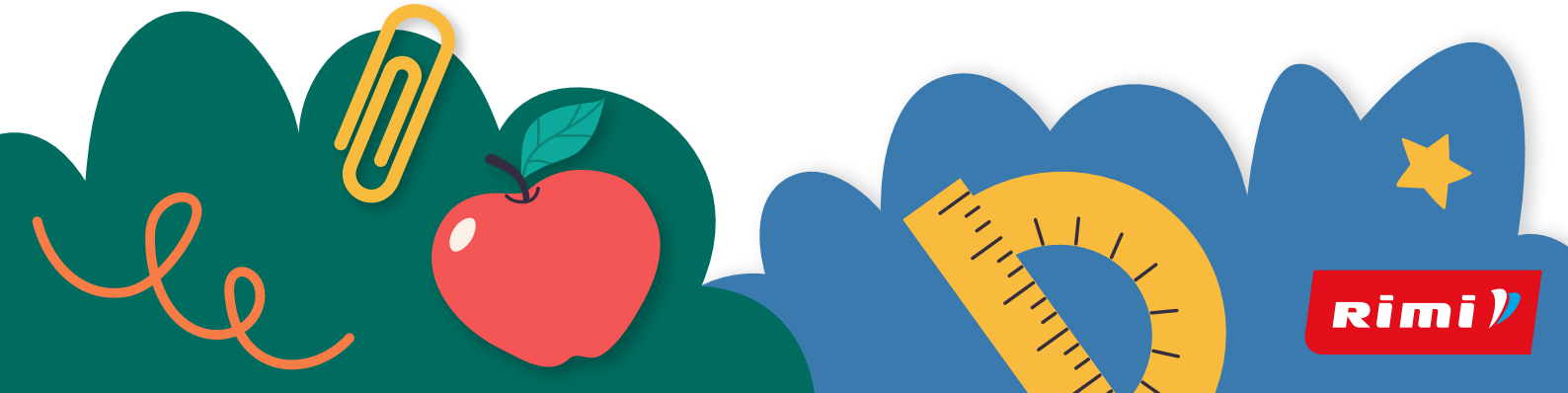

1+9 0+5 4+4 6+4

1+5 4+7 4+5 6+4

0+10 2+5 2+4 8+2 5+7

9+3 7+3 2+8 9+1 1+4

1+4 8+2 3+7 6+4 3+4 9+3

4+6 3+5 10+0 5+5 0+5

9+2

5+5 2+4 0+5 4+4 1+5 0+10

Sujunk valandas su laikrodžiais

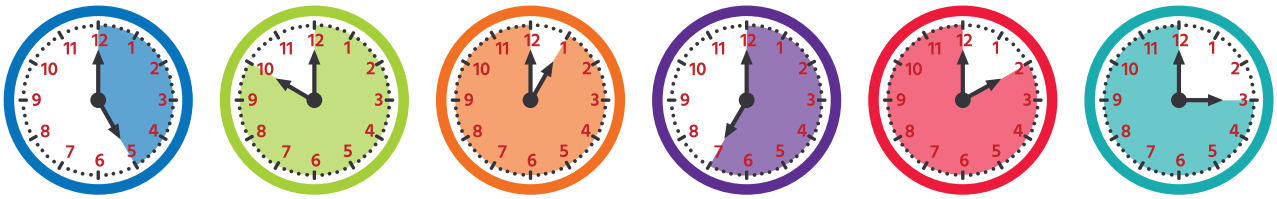

1 2 3 4 5 6 7 8 9 10 11 12

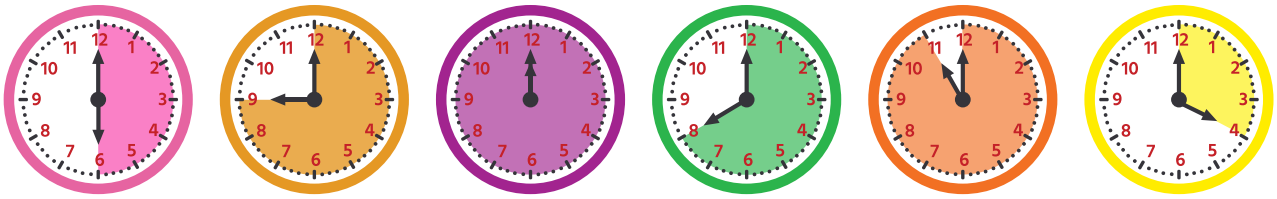

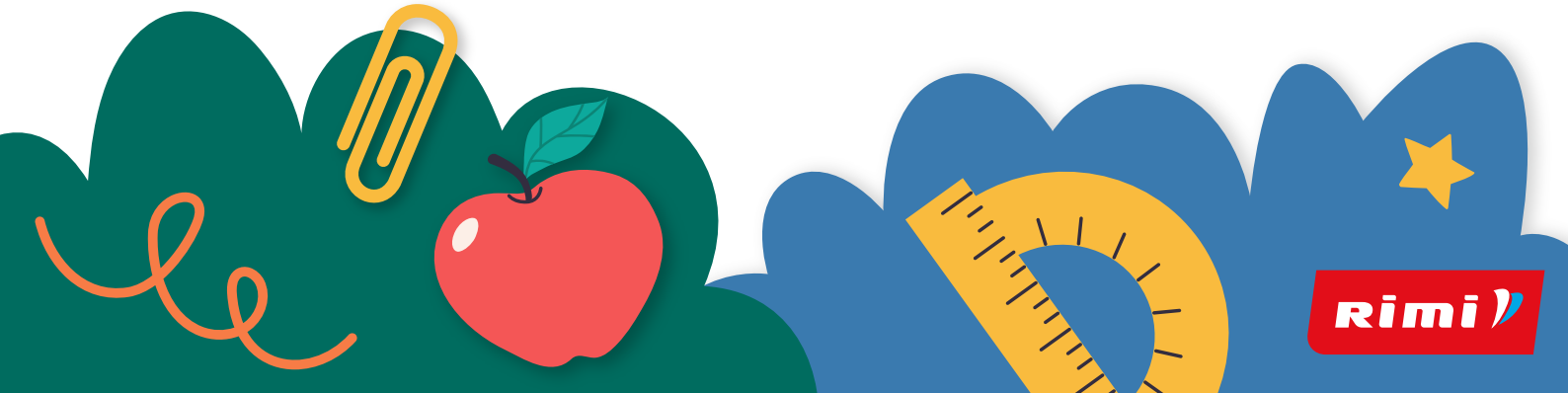

Surask trūkstamas namo dalis

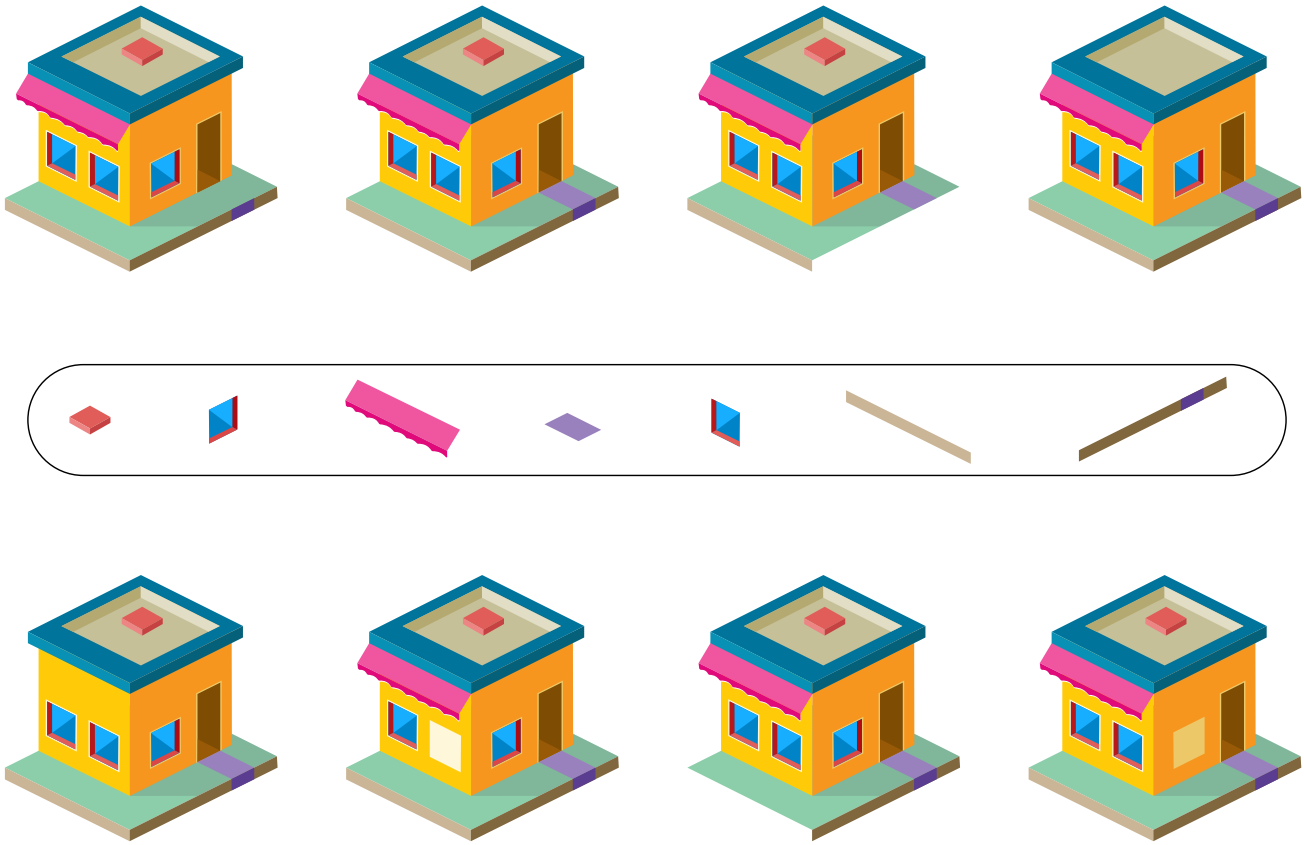

Padėk piratams surasti lobį

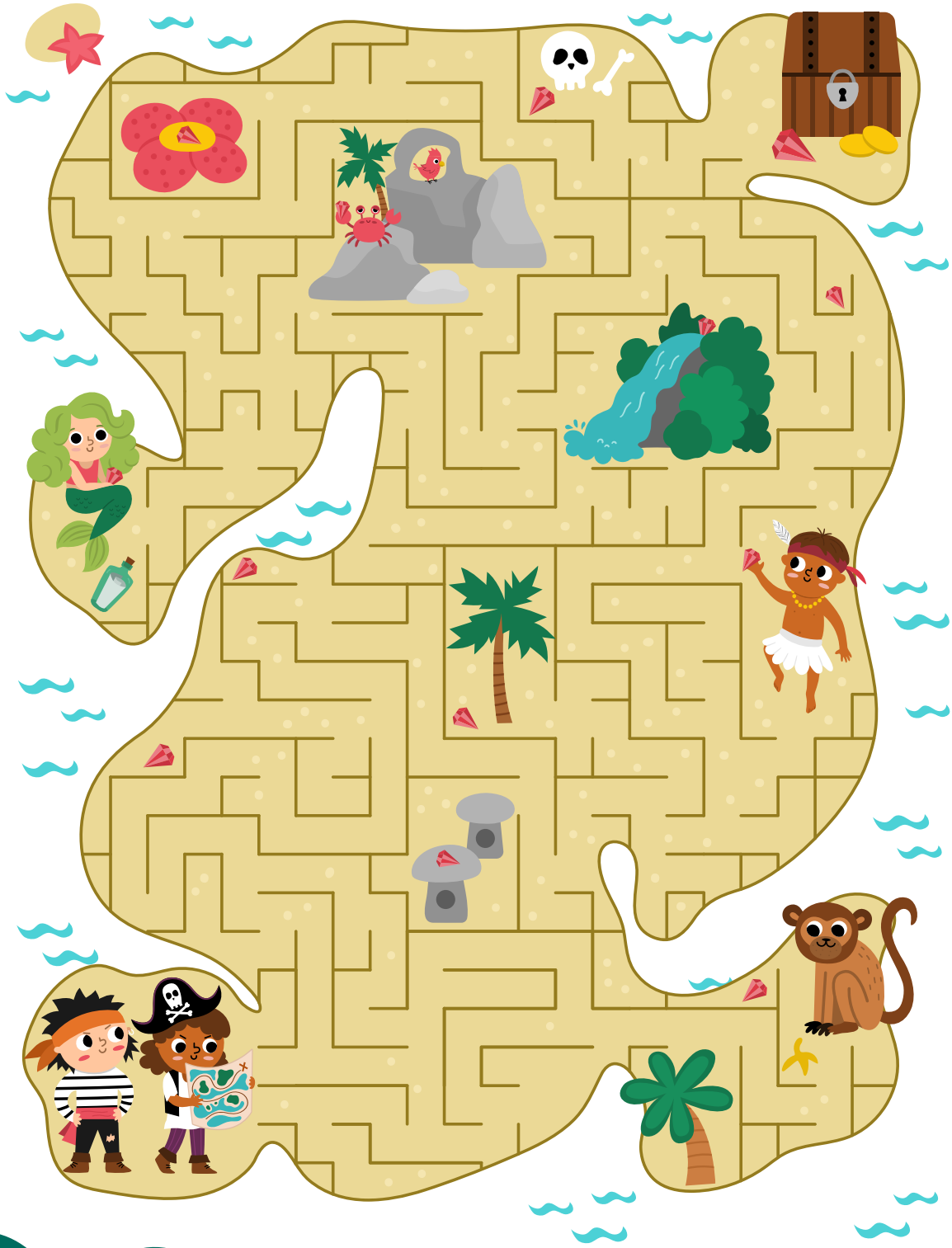

Suskaičiuok ir nuspalvink

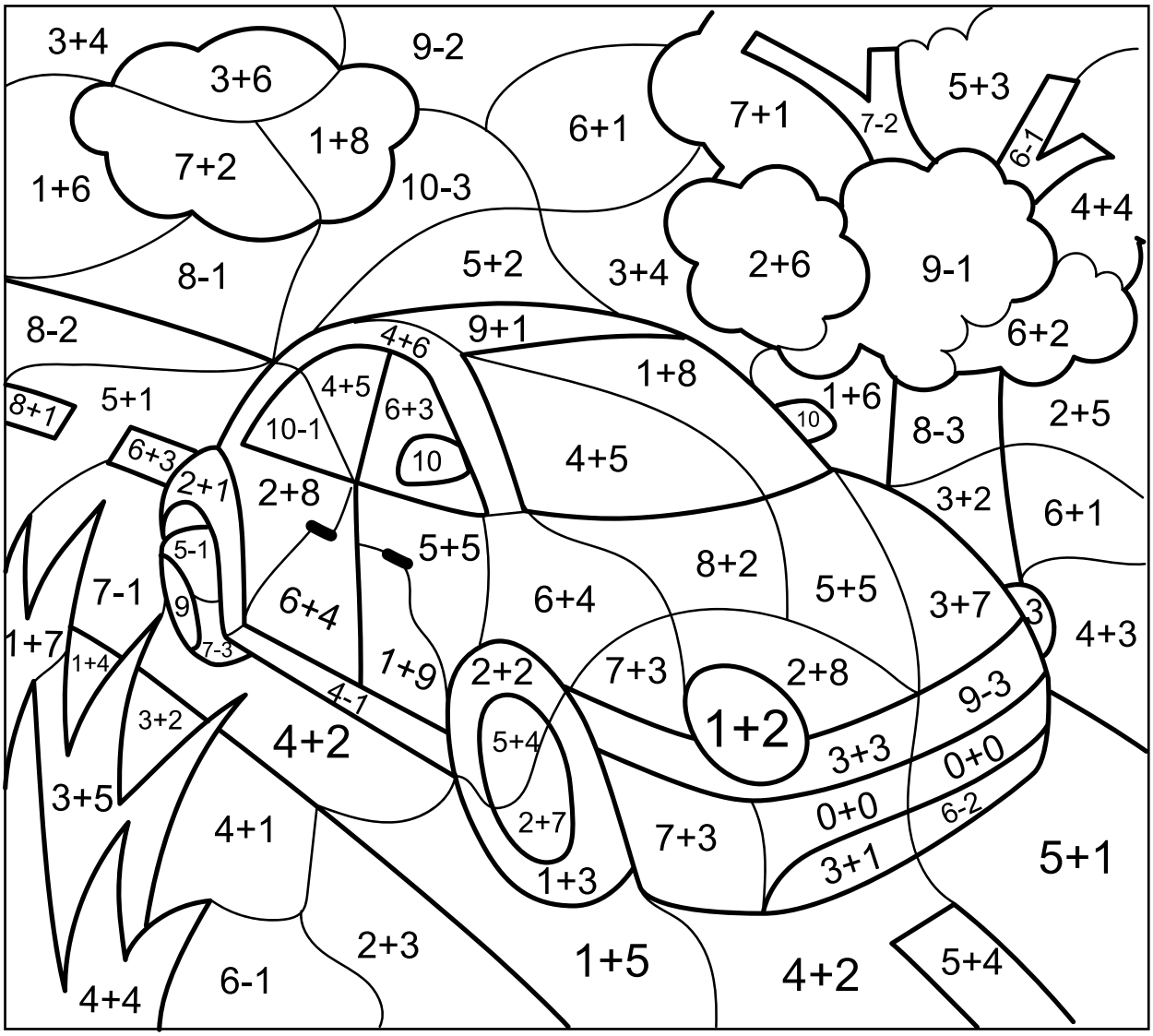

3 = 4 = 5 = 6 =

7 = 8 = 9 = 10 =

Padėk mašinytei nuvažiuoti per žalią šviesą

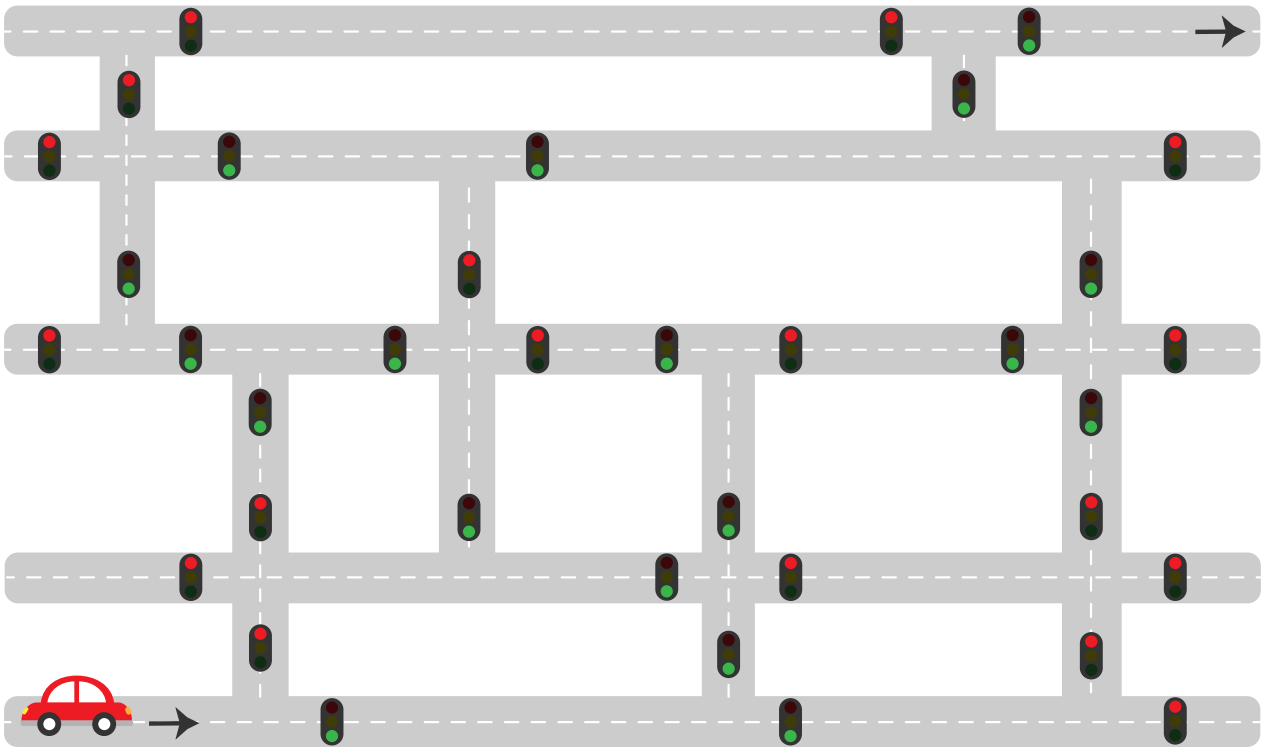

Daugiau, mažiau arba lygu

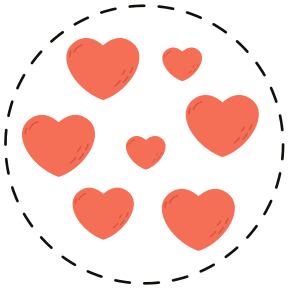

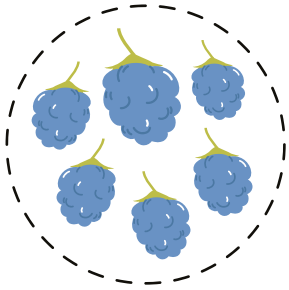

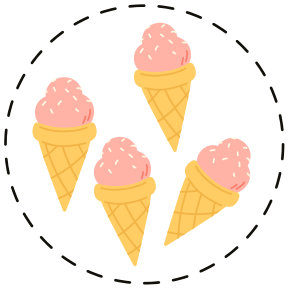

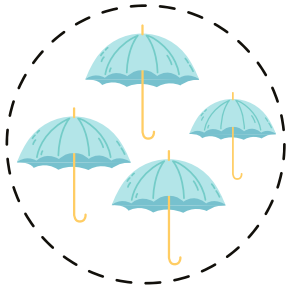

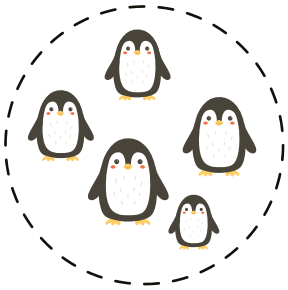

><=

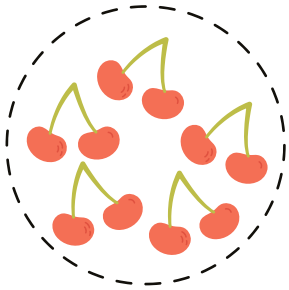

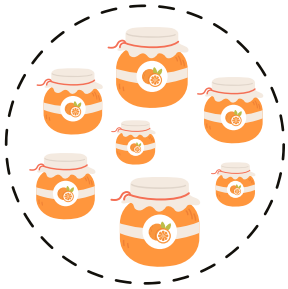

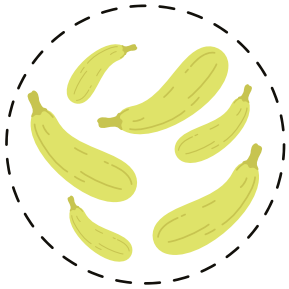

Iš kokių dalių sudėta kiekviena figūrėlė?

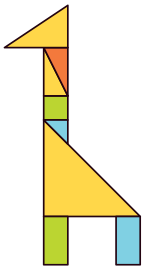

a

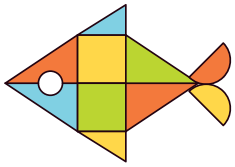

b

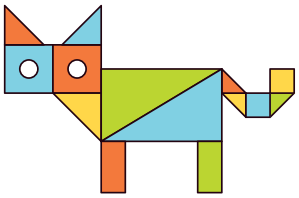

c

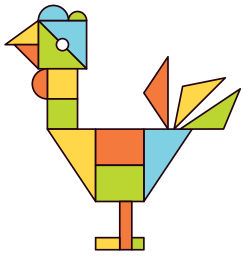

d

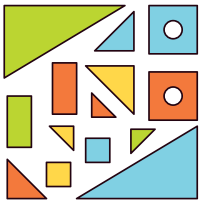

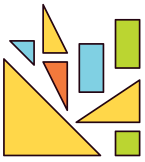

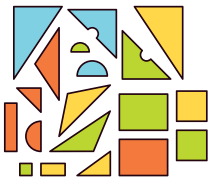

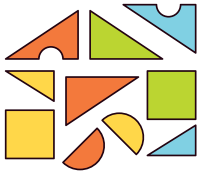

Padėk mergaitei suskaičiuoti pieštukus

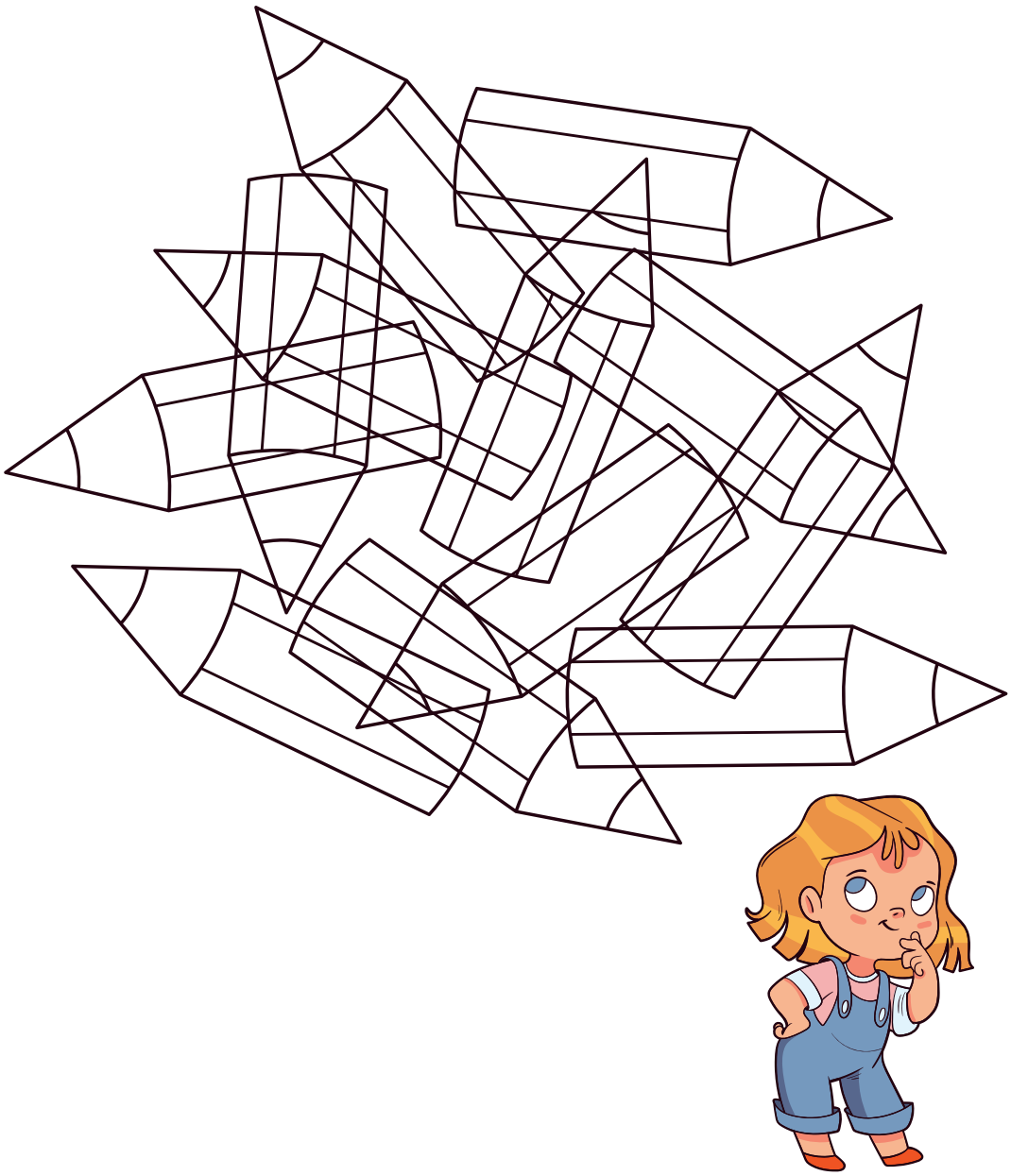

Surask 10 pasislėpusių gyvūnėlių

1 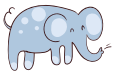

2 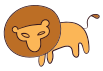

3 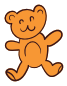

4 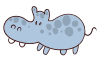

5 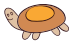

6 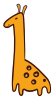

7 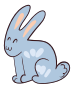

8 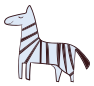

9 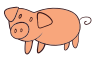

10 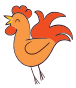

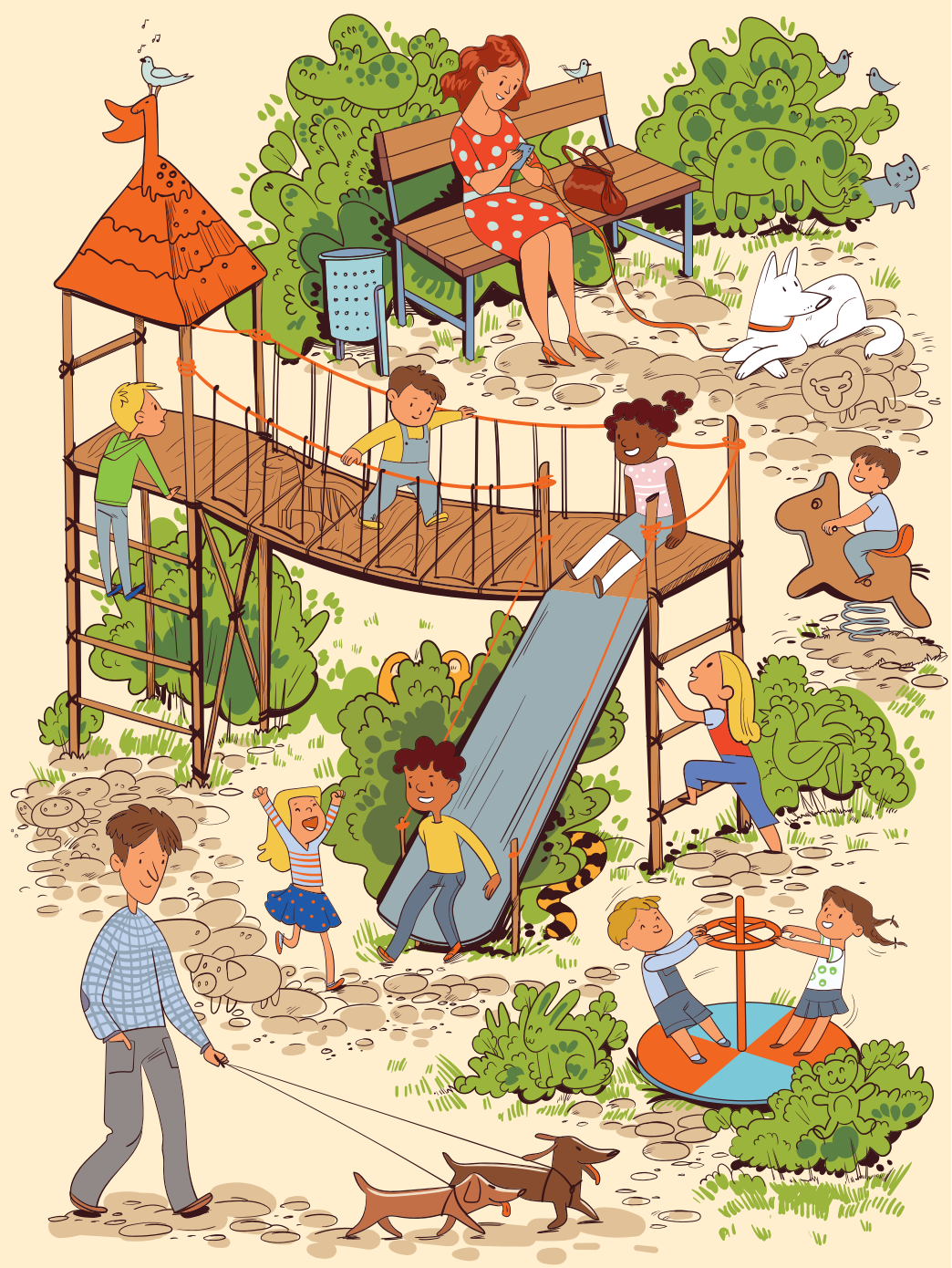

Atlik atimties veiksmus

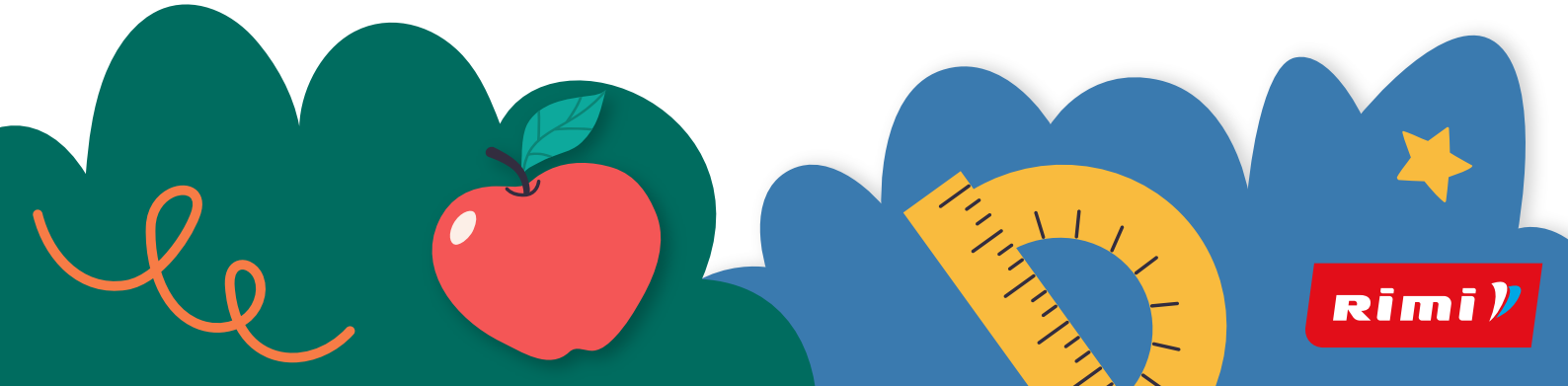

6 - 3=	8 - 5=	7 - 1=
3 - 1=	9 - 1=	4 - 3=
7 - 2=	4 - 4=	9 - 8=
8 - 4=	6 - 5=	1 - 0=
1 - 1=	7 - 3=	6 - 5=
3 - 0=	2 - 1=	4 - 2=

Surask kelią ir nuspalvink

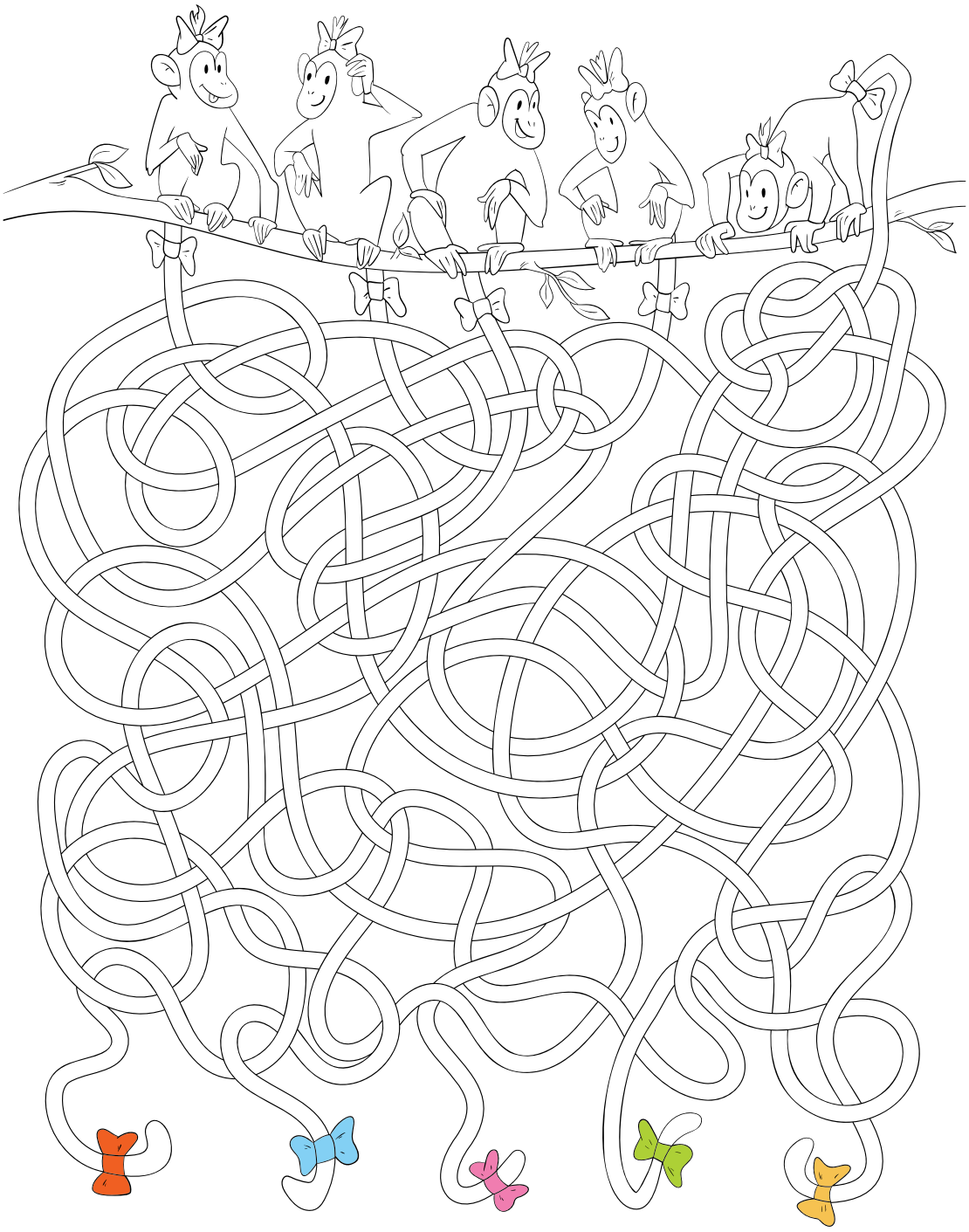

Atkartok piešinį

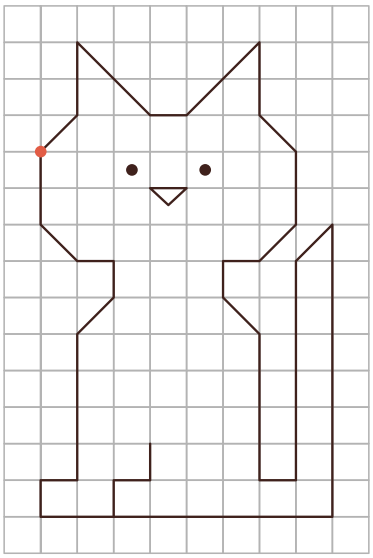

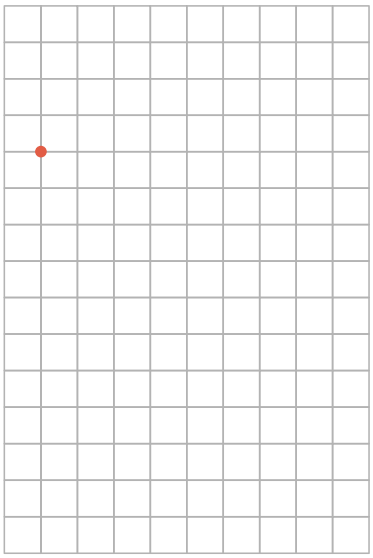

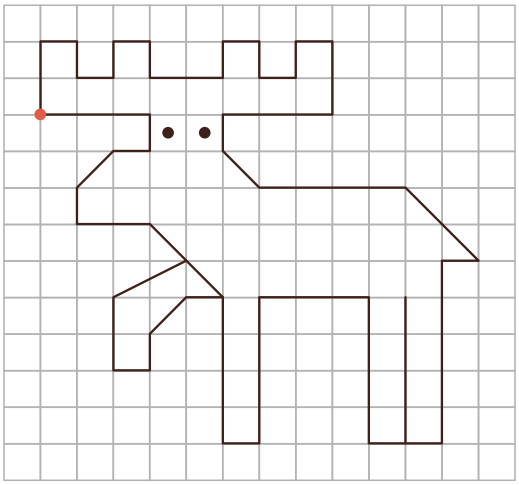

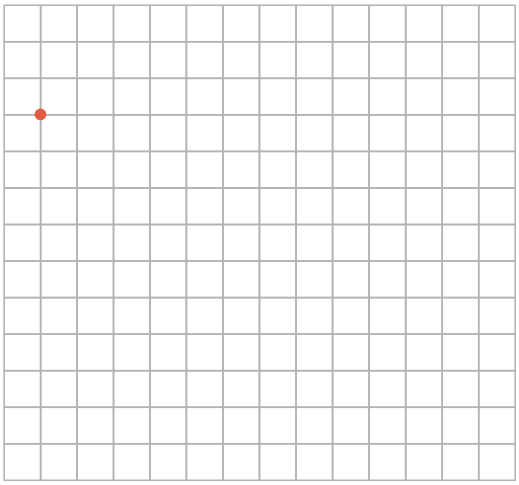

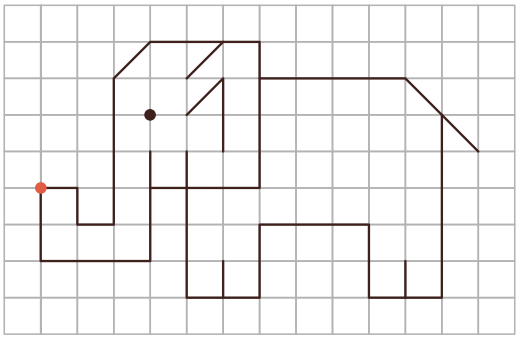

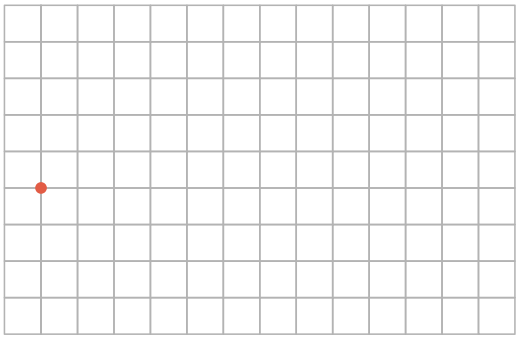

Atsakymai

11 puslapis

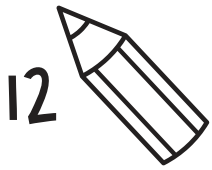

12 puslapis

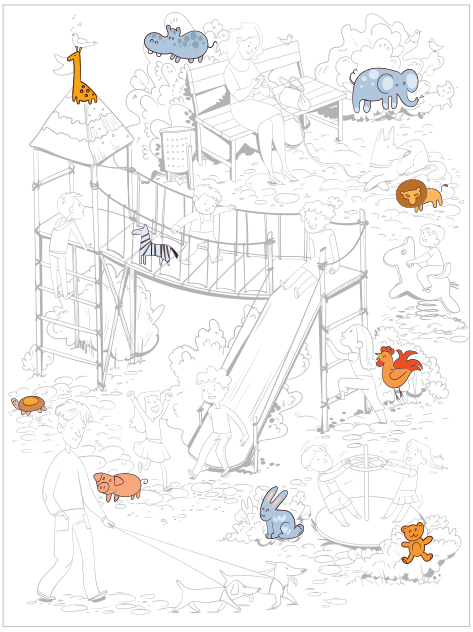