ŠEIMOS

užduočių knygelė

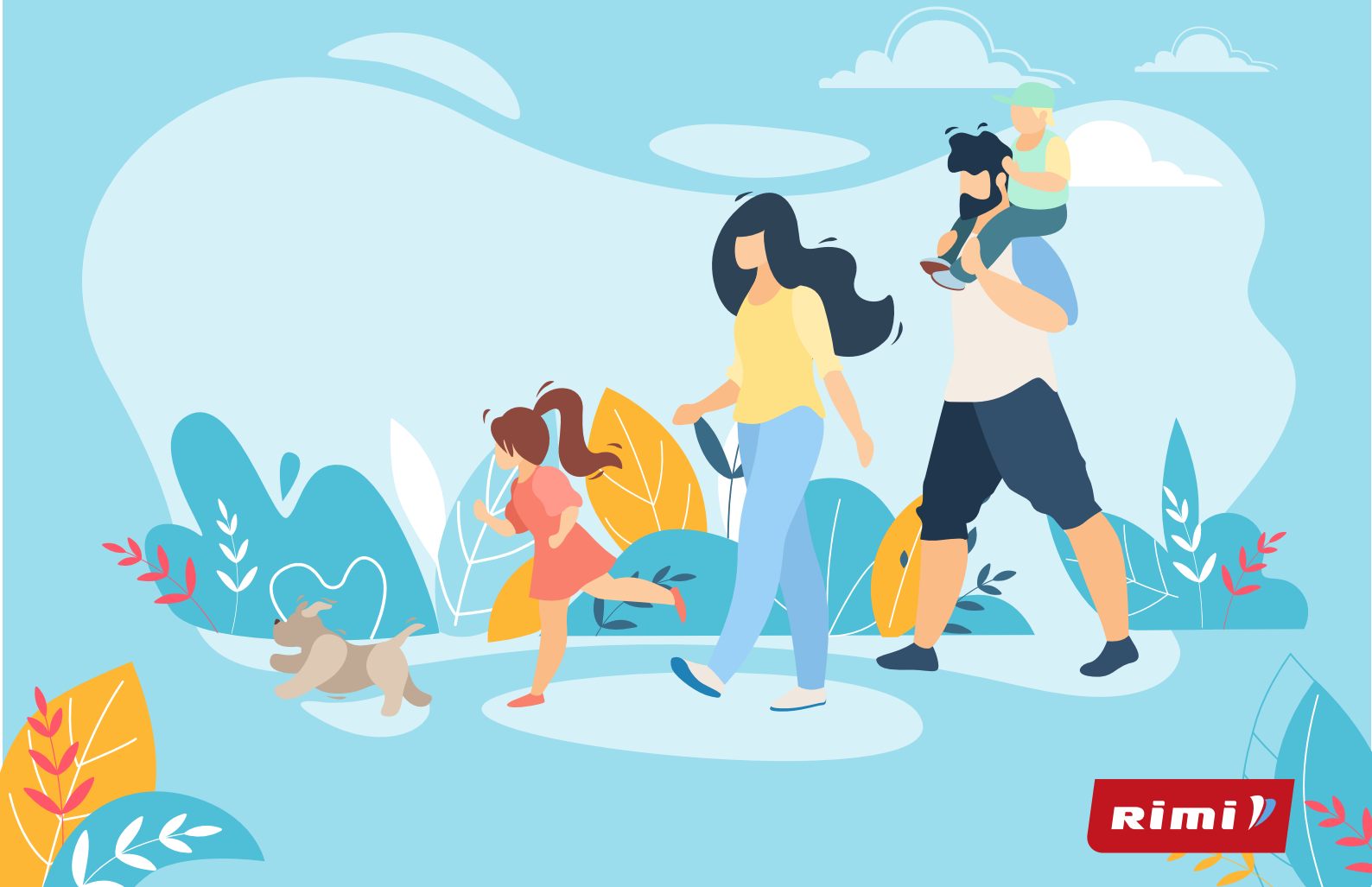

Rimi

Surask 8 paslėptus daiktus

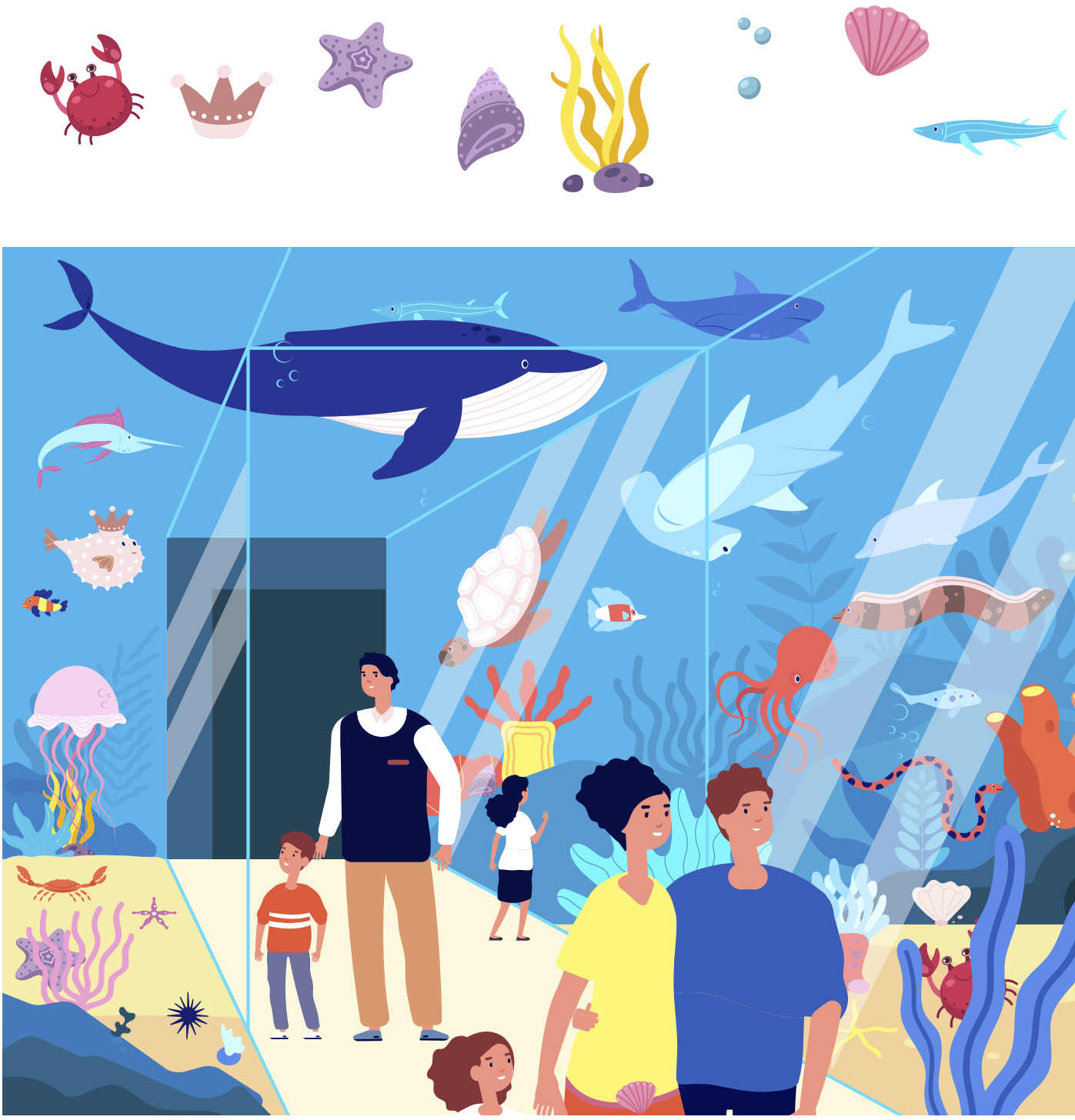

Rimi

Suskaičiuok

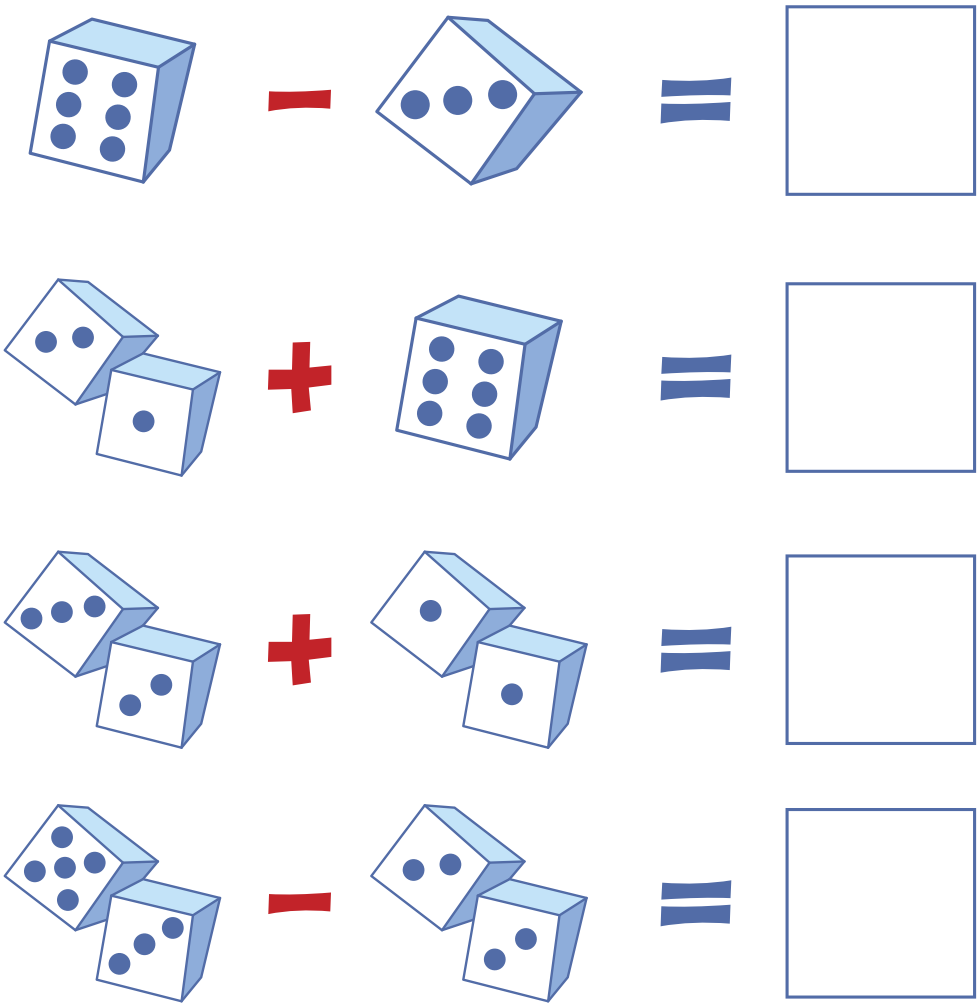

Surask du vienodus kvadratėlius

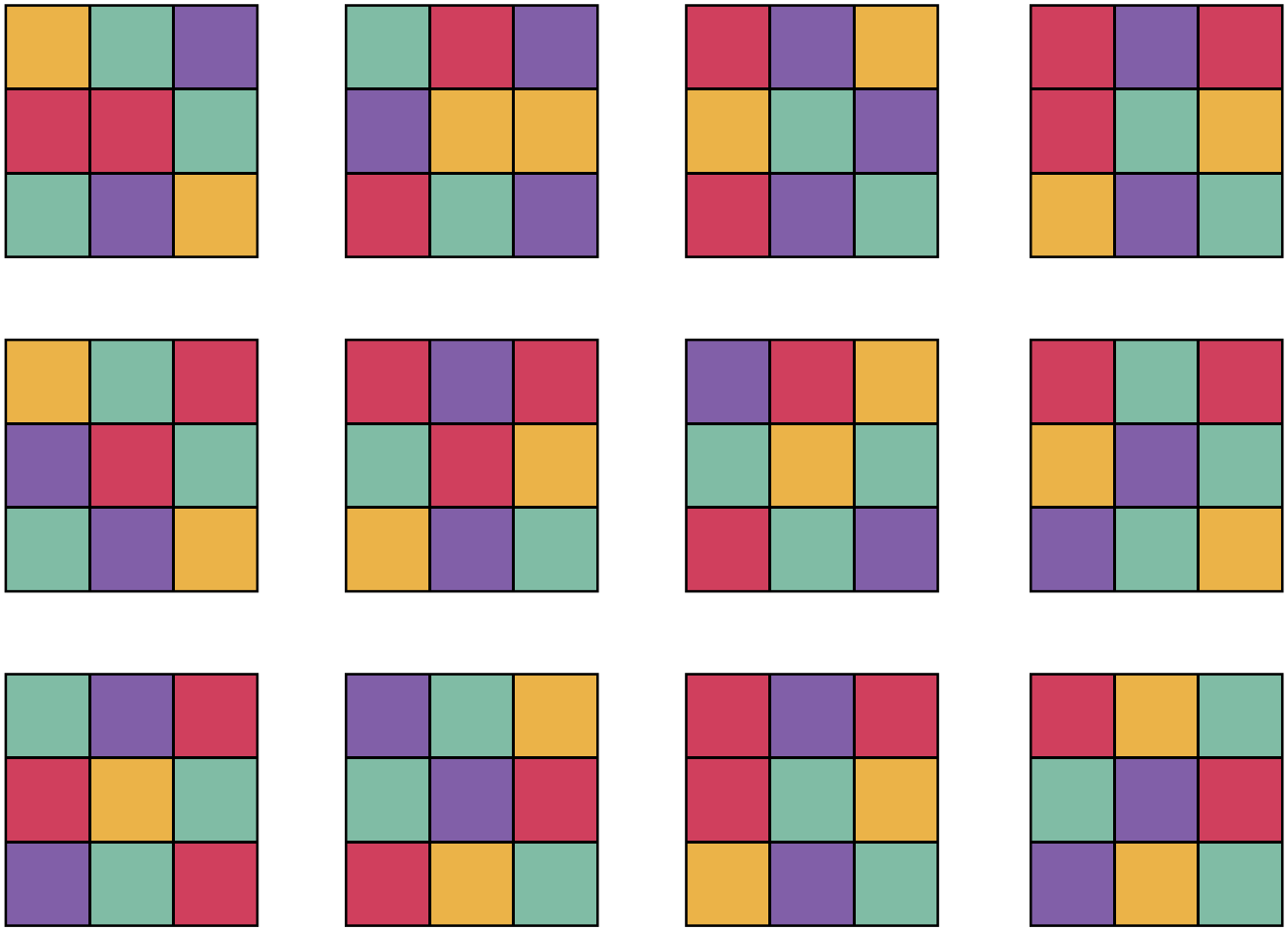

Surask 10 skirtumų

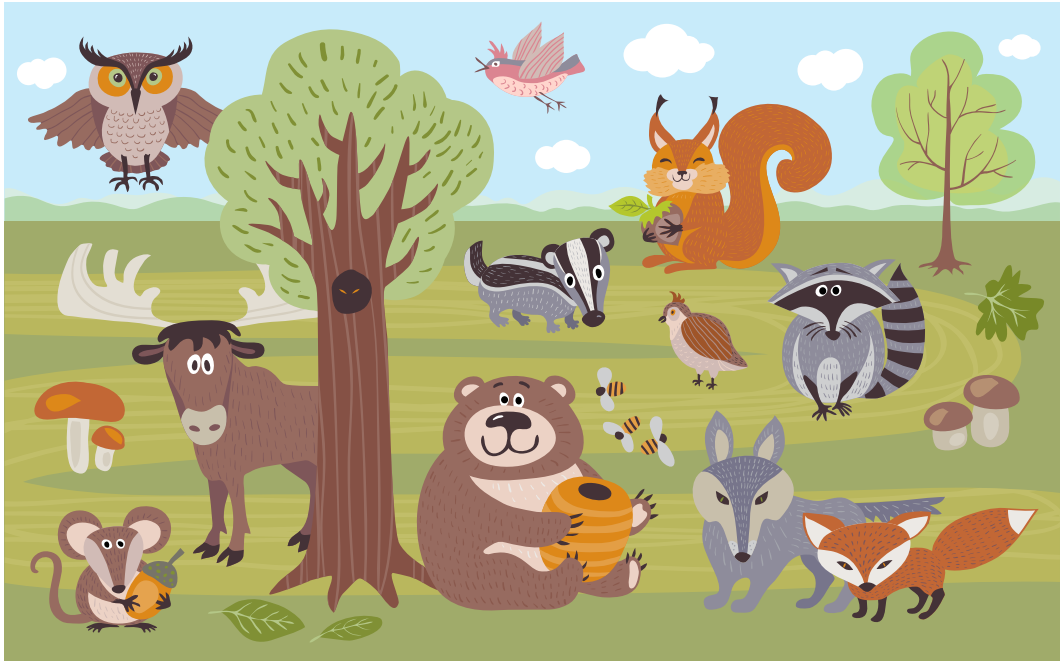

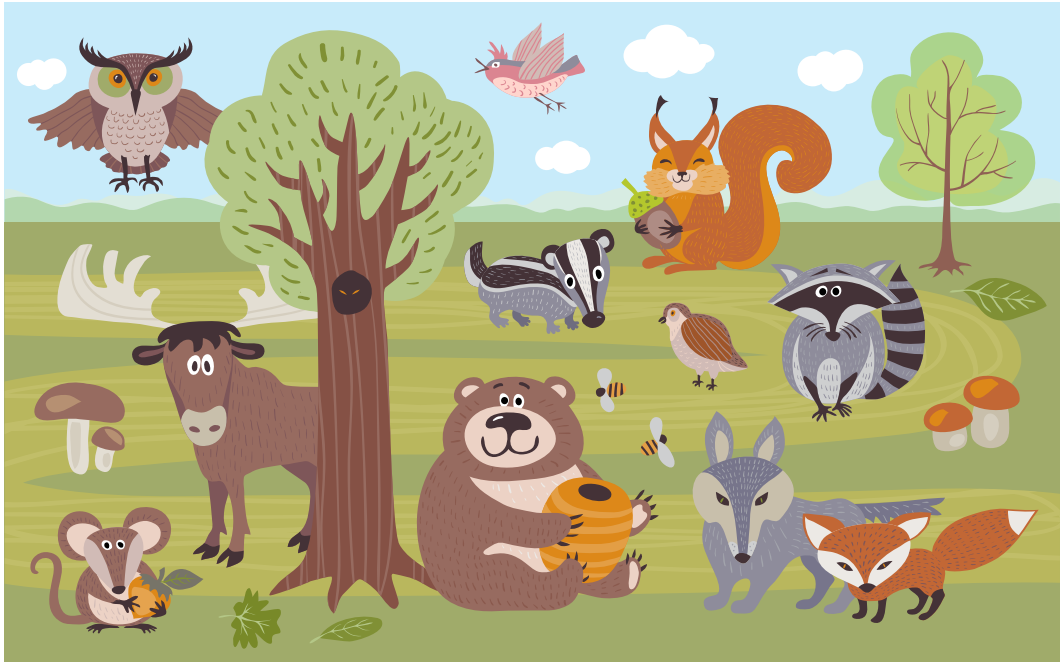

Sujunk taškus

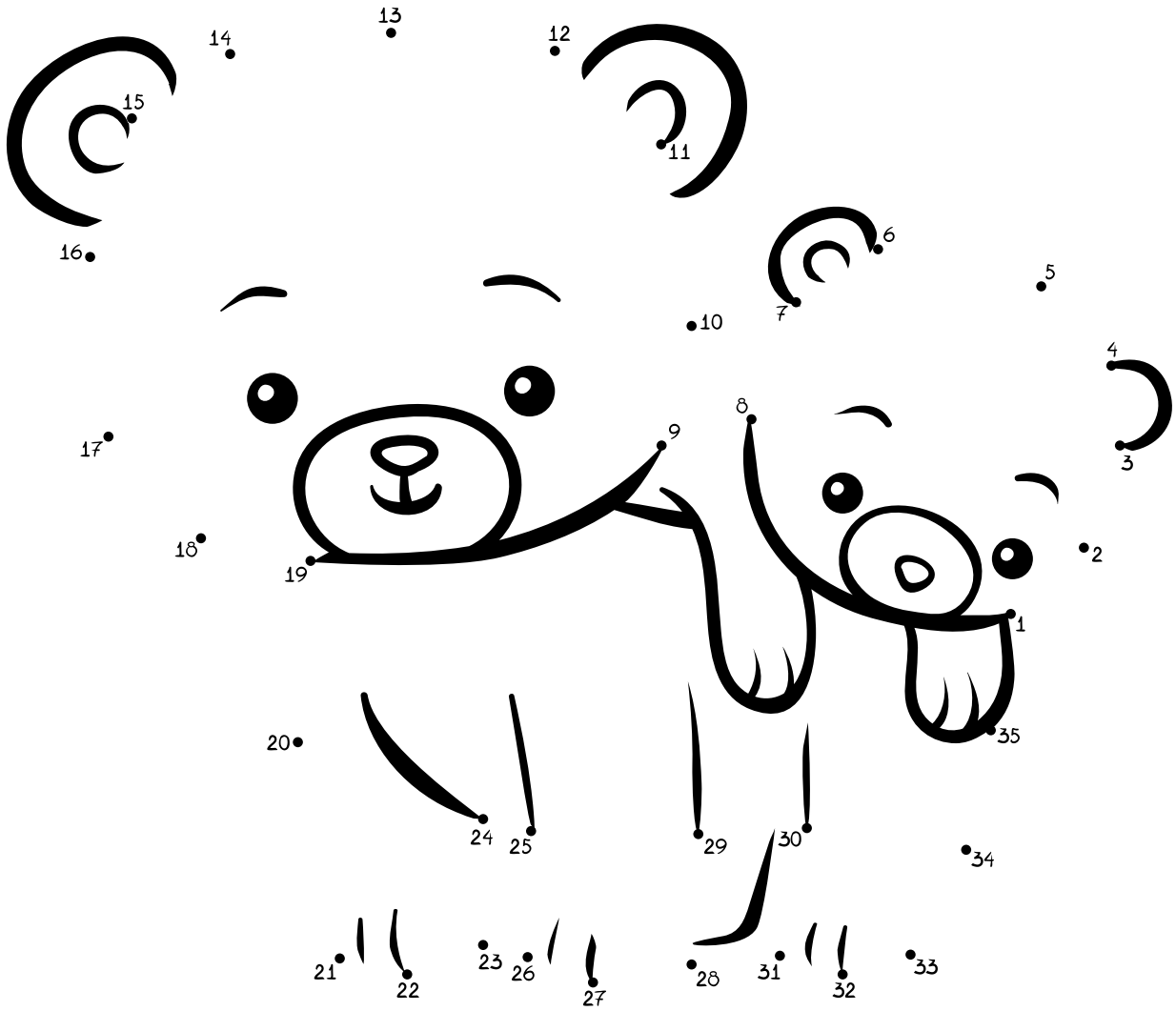

Įmink mįslę

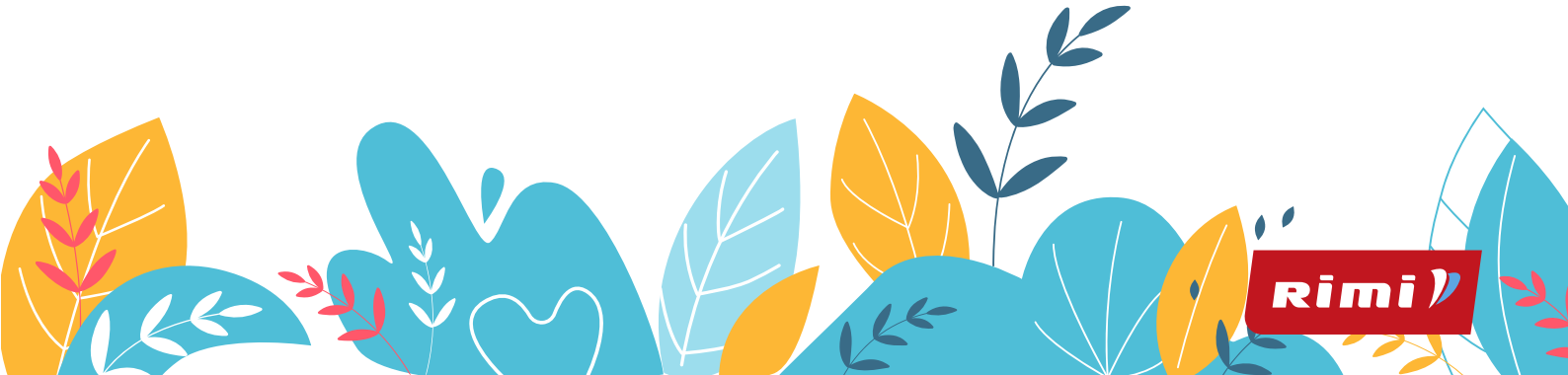

Eina be kojų,
Muša be rankų.
Kas?

O I R I D

A K S L

Nuspalvink

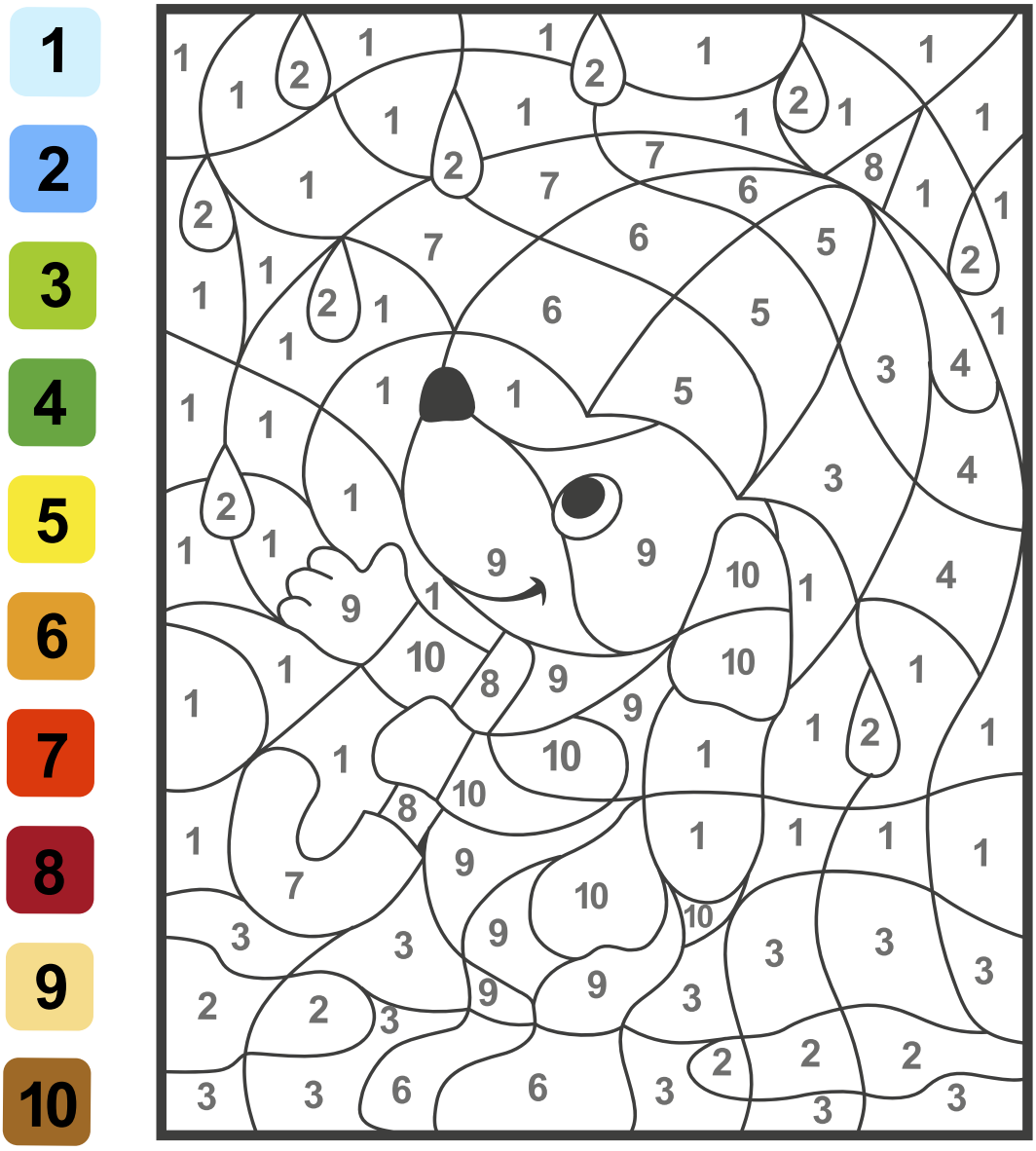

Surask du vienodus paukščiukus

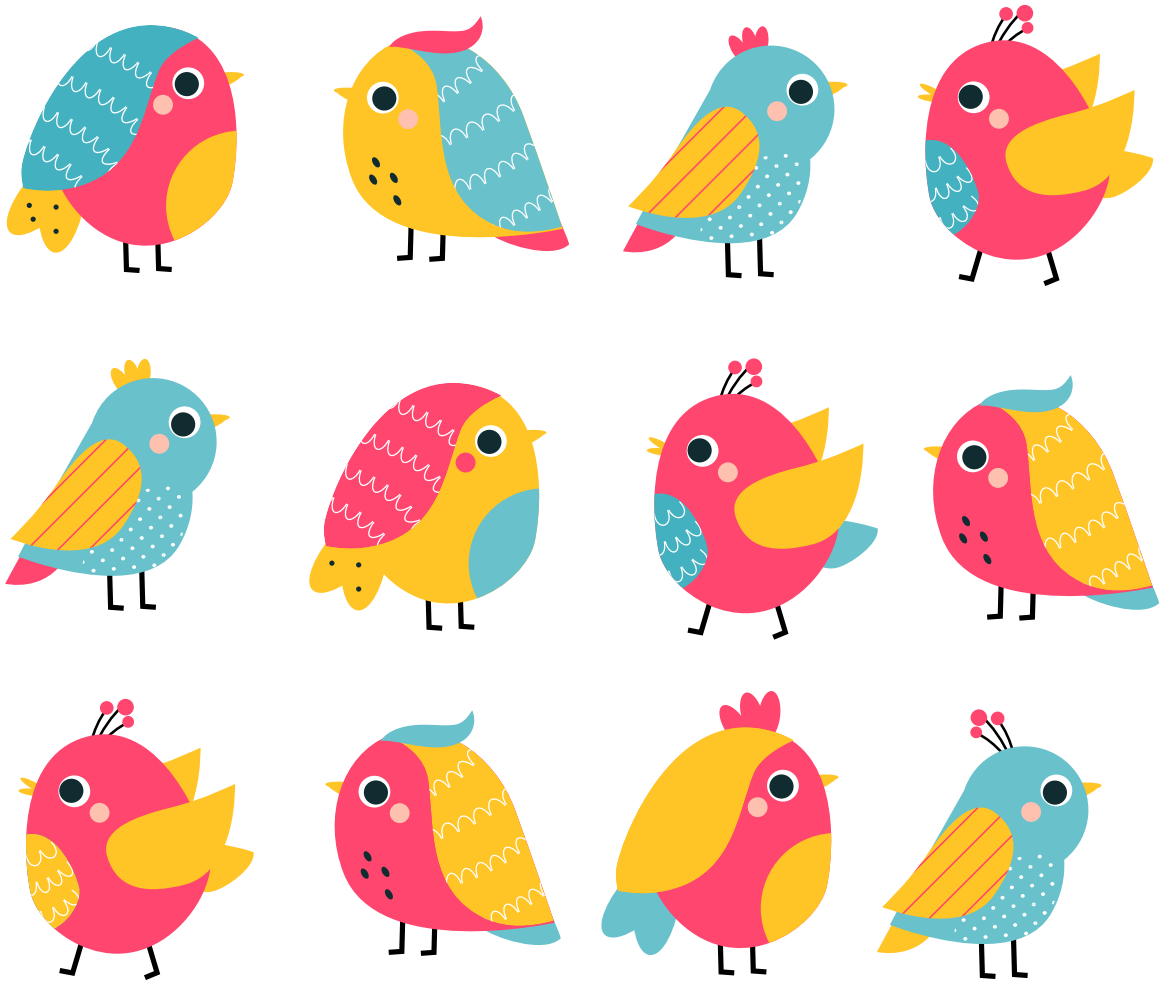

Nuspalvink

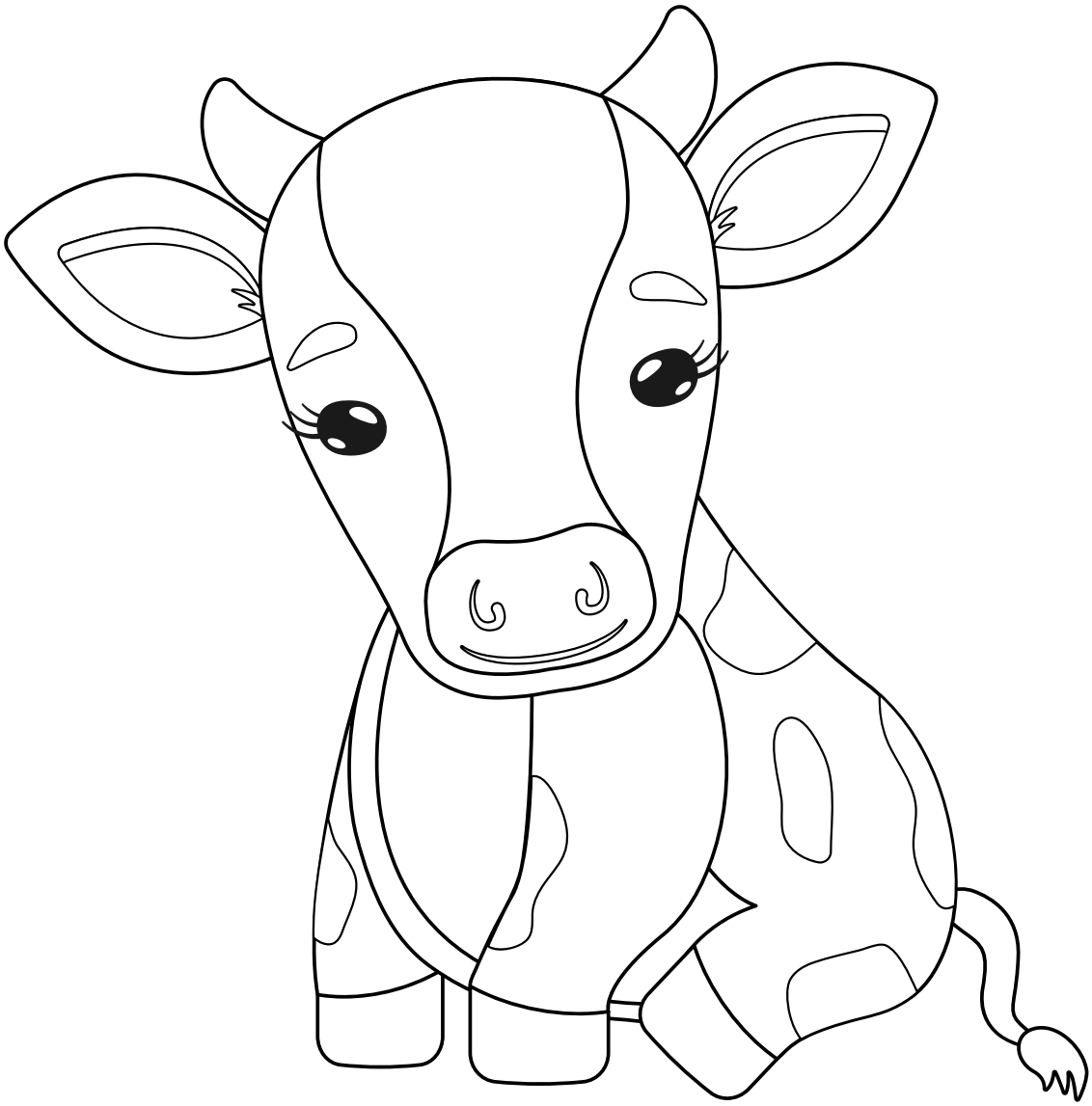

Suskaičiuok gyvūnėlius

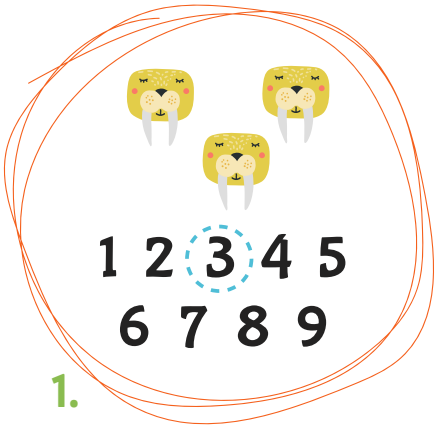

1.

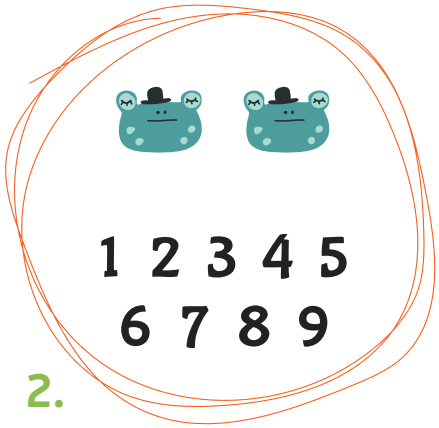

2.

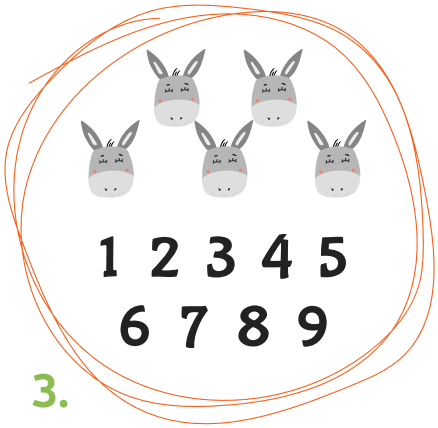

3.

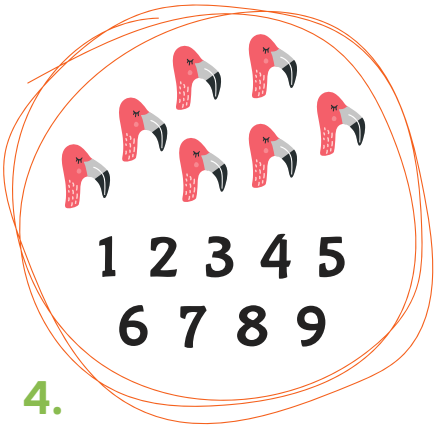

4.

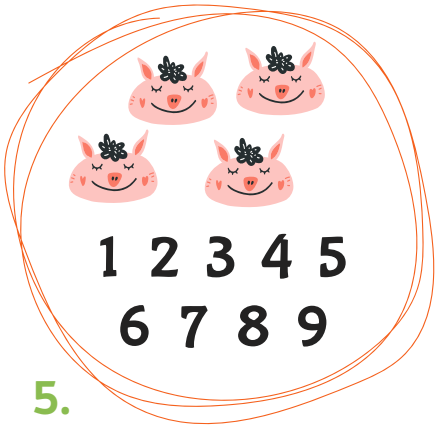

5.

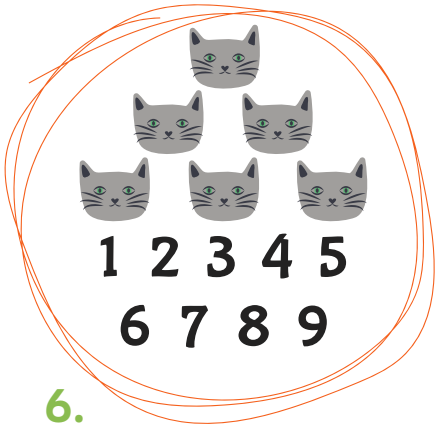

6.

Suskaičiuok kačiukus ir vaivorykštes

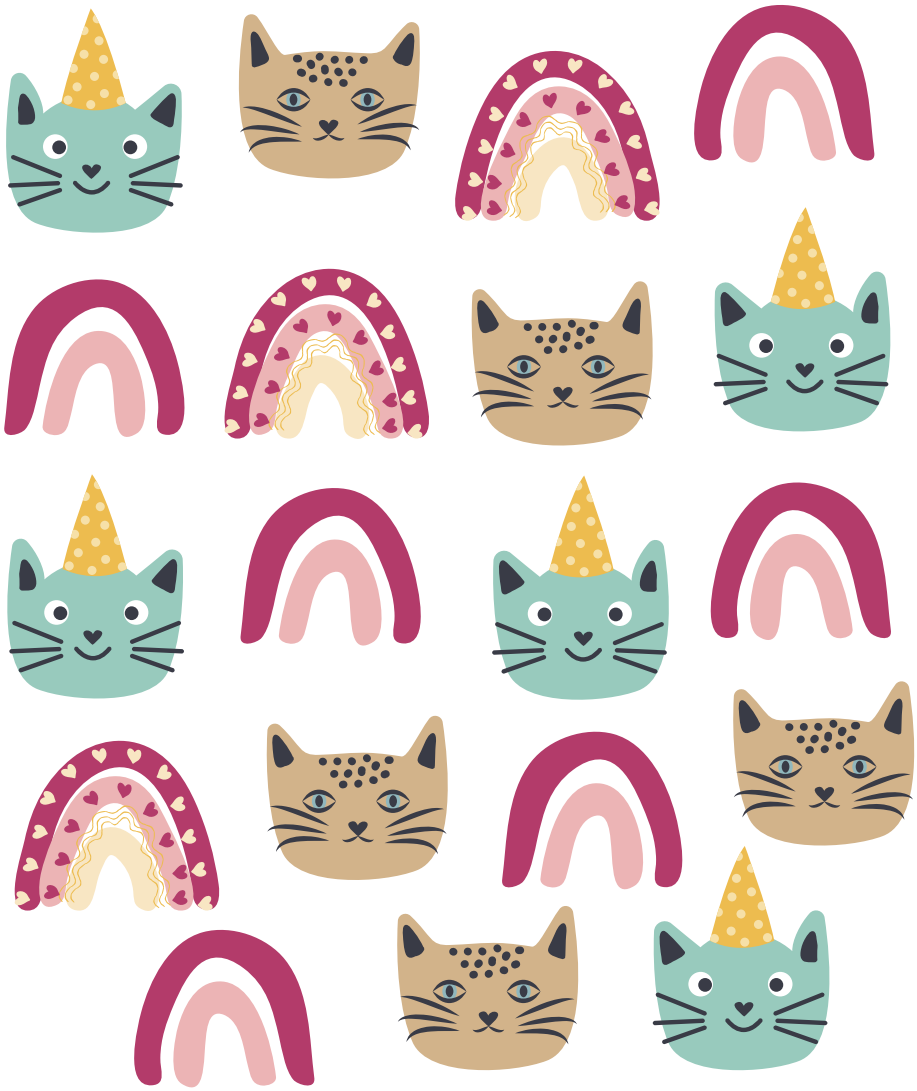

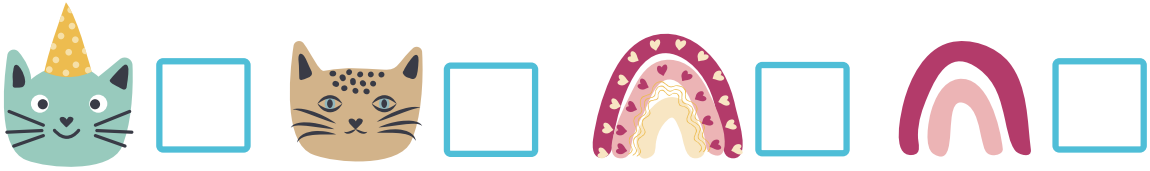

Rimi

Nupiešk kelią kirmėliukams

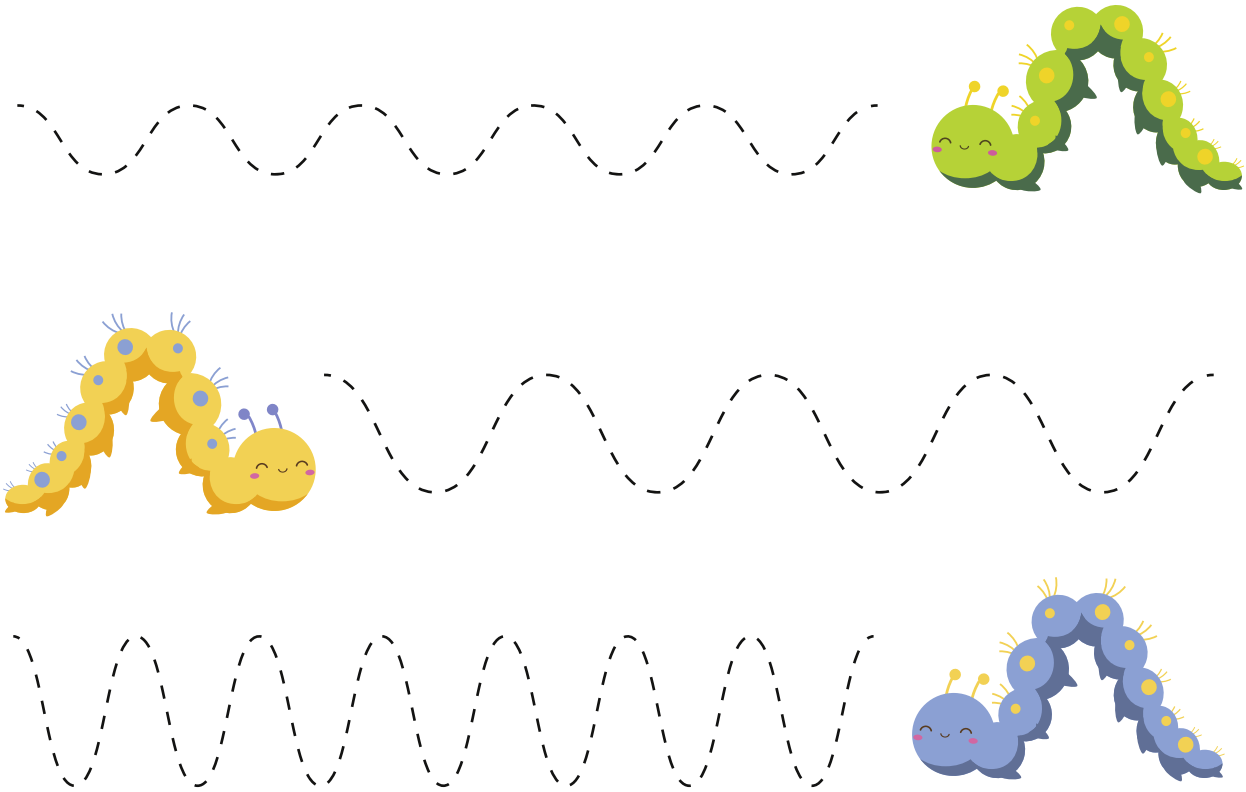

Surask vienodas picas

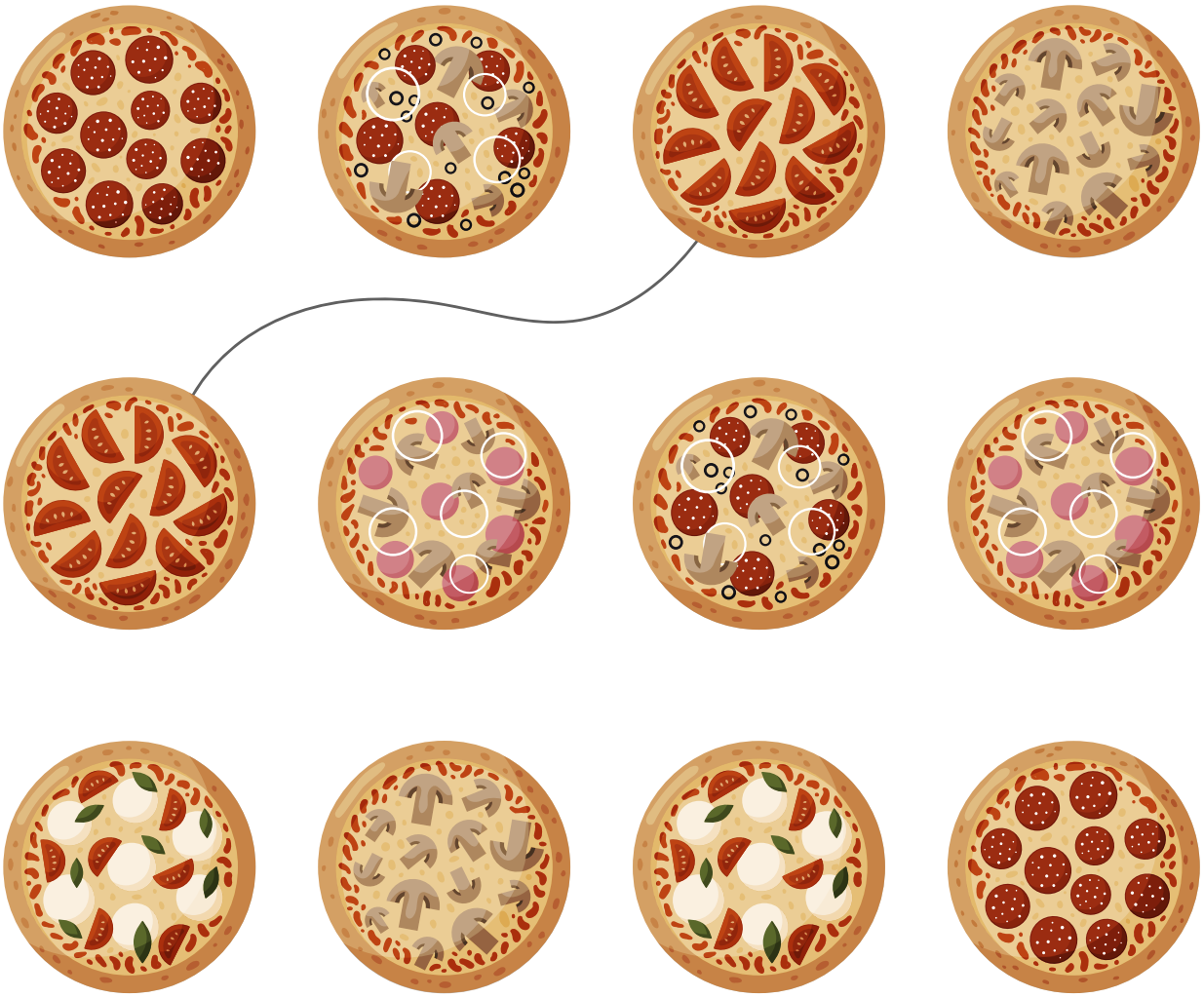

Padėk tėčiui nueiti pas šeimyną

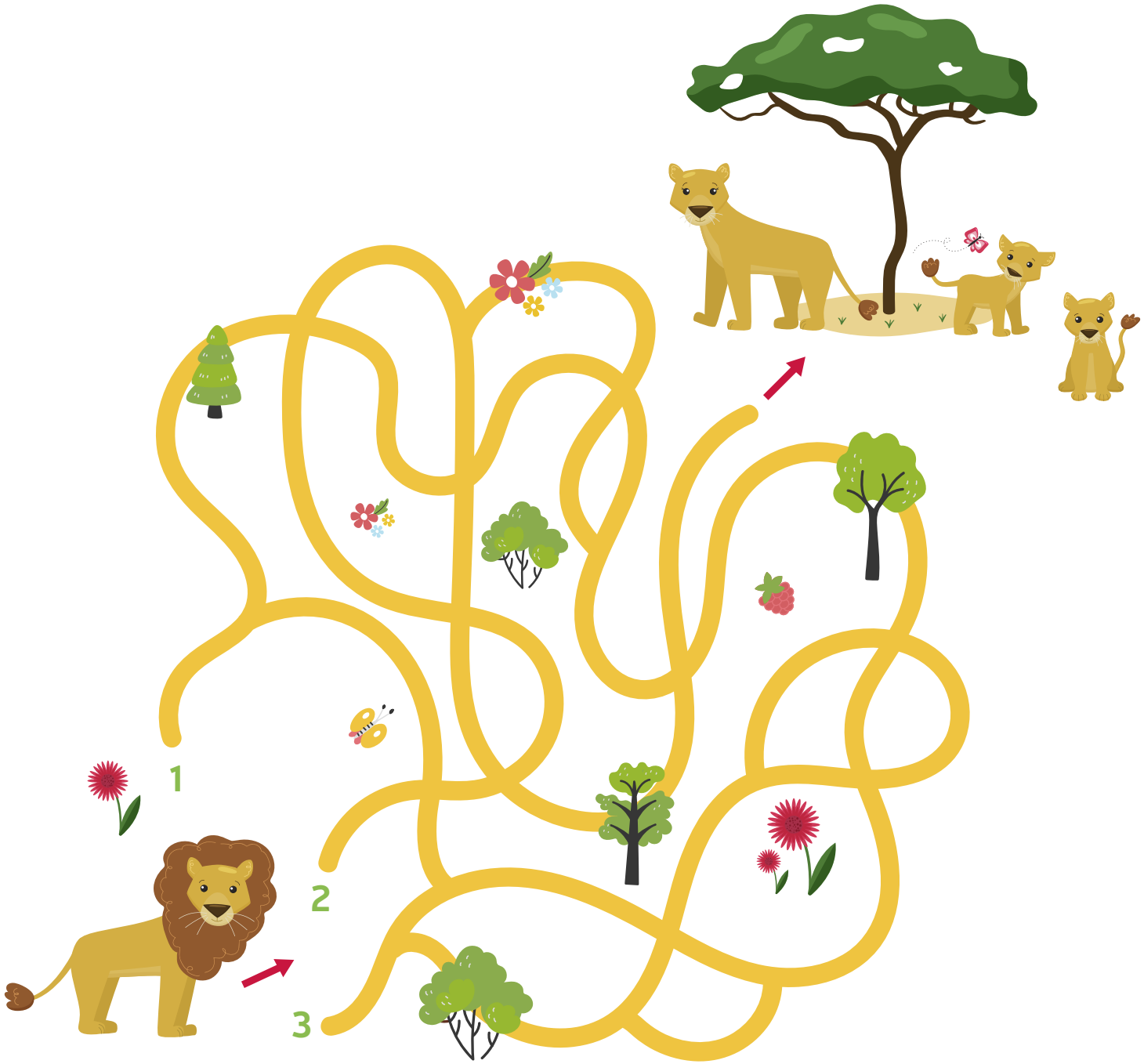

Atsakymai

1 puslapis

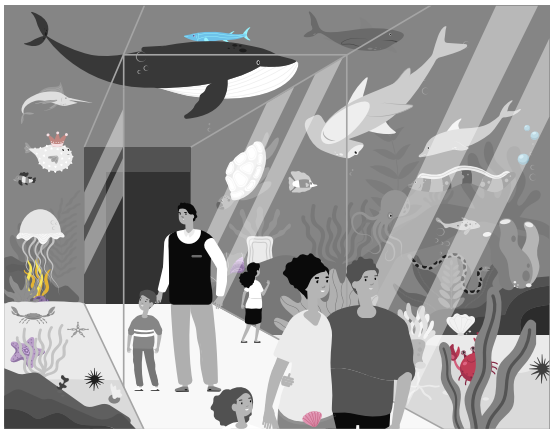

2 puslapis

3, 9, 7, 4

3 puslapis

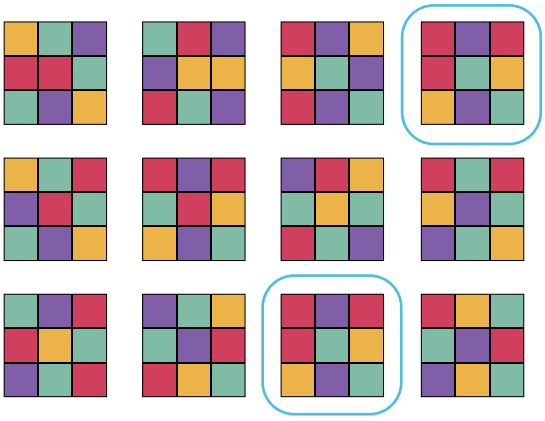

5 puslapis

Laikrodis

4 puslapis

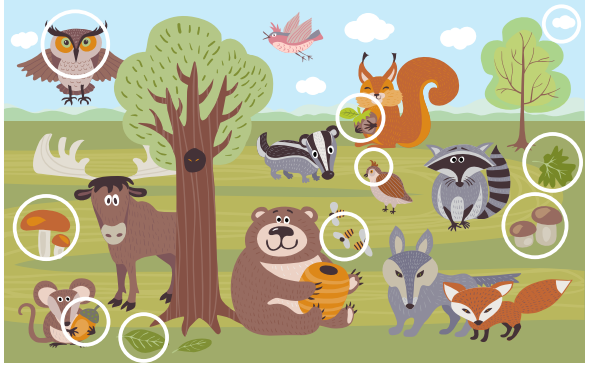

6 puslapis

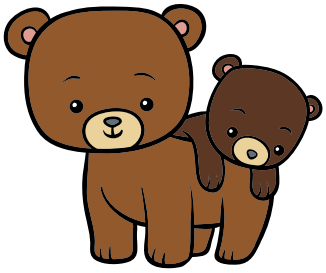

7 puslapis

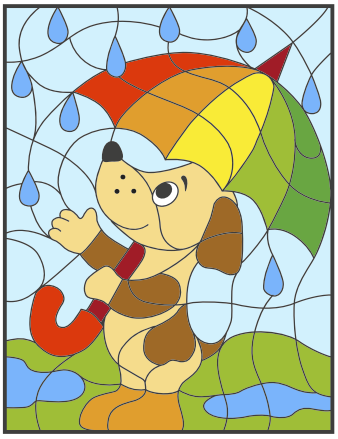

10 puslapis

1 3 2 2 3 5

4 7 5 4 6 6

11 puslapis

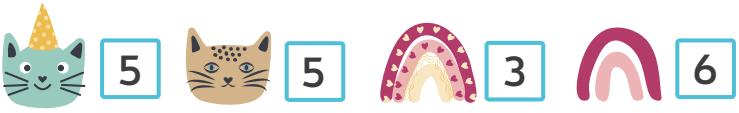