RUDENS

užduočių knygelė

Rimi

Surask du vienodus grybus

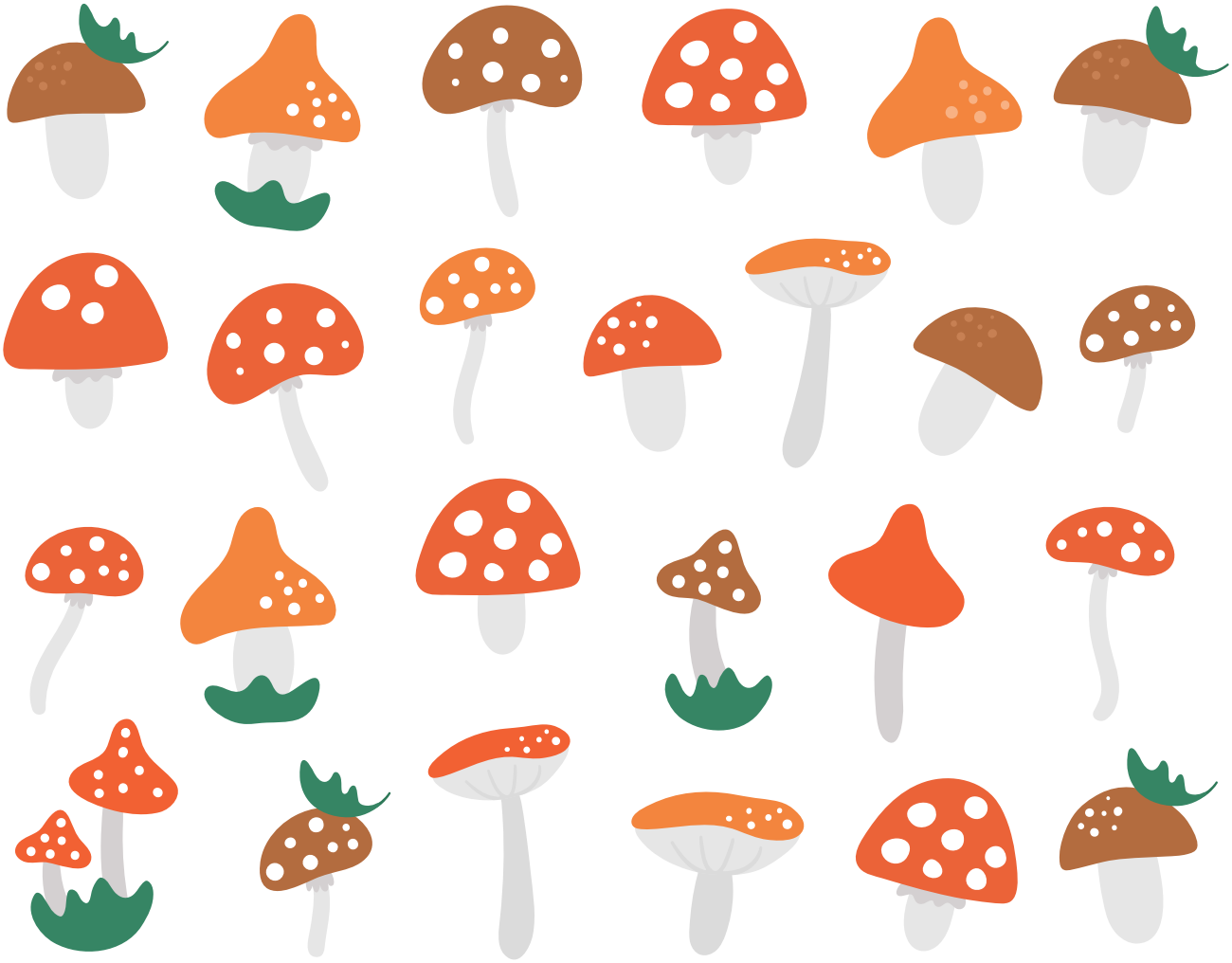

Surask 15 skirtumų

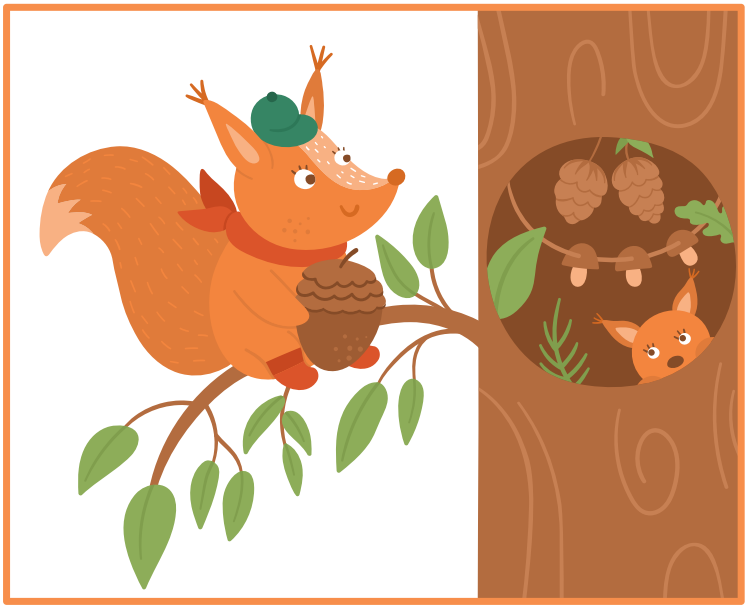

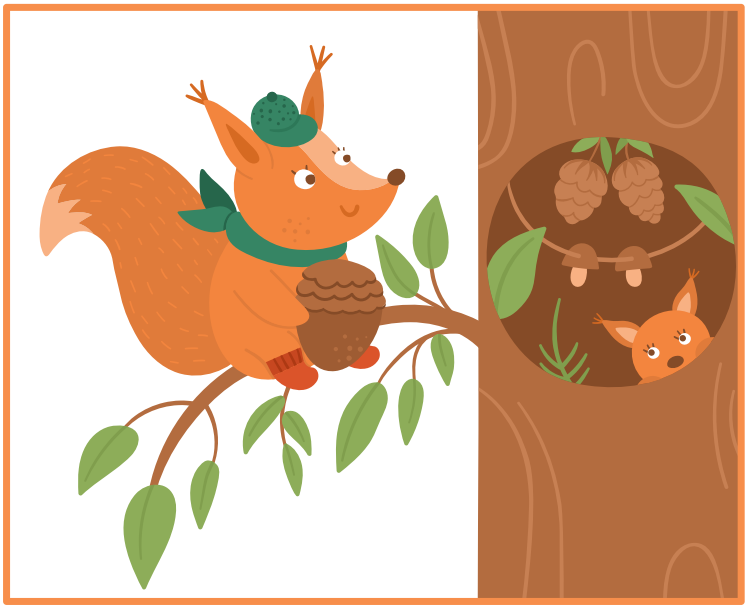

Padėk paukštukui pasiekti uogas

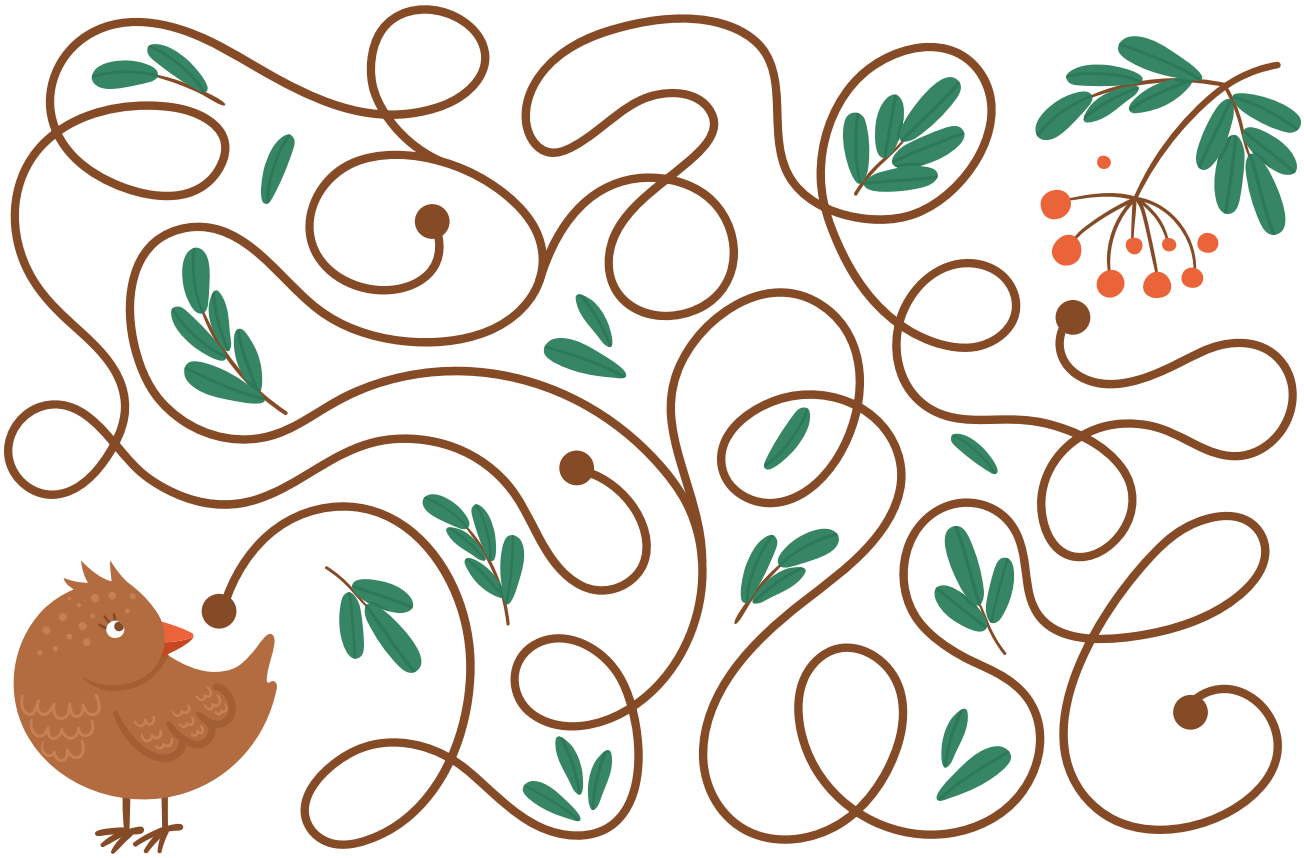

Nuspalvink skaičius

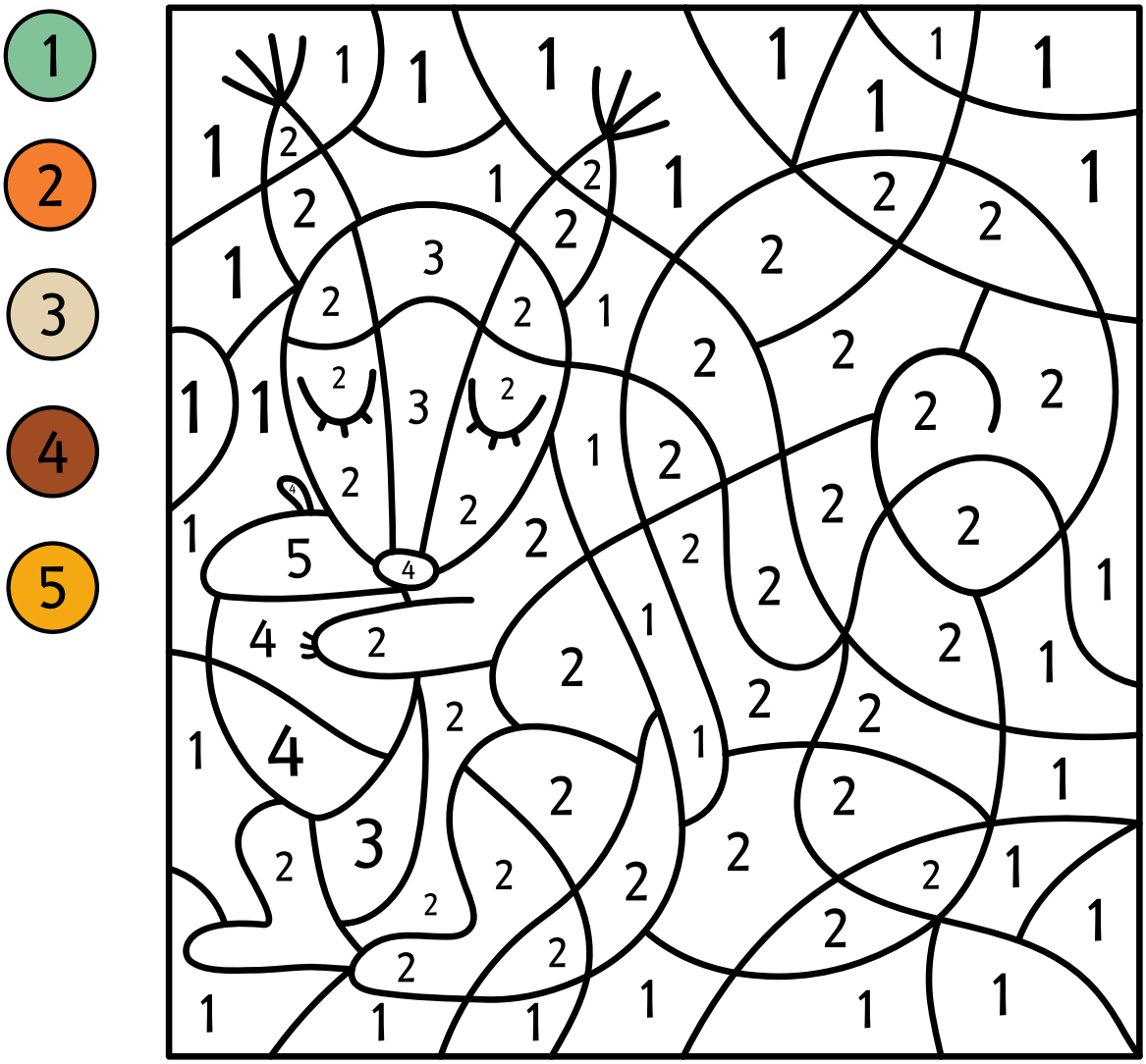

Suskaičiuok miško gyventojus

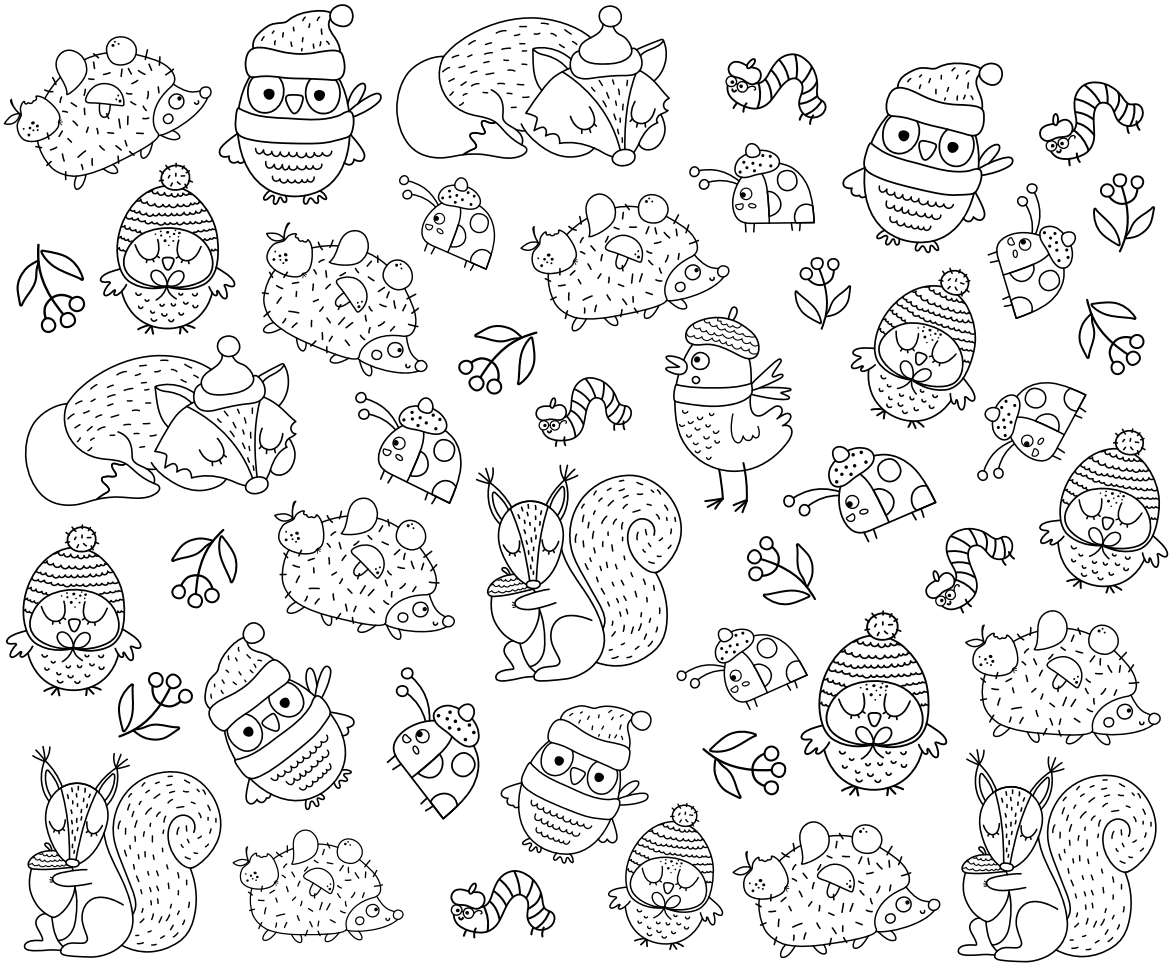

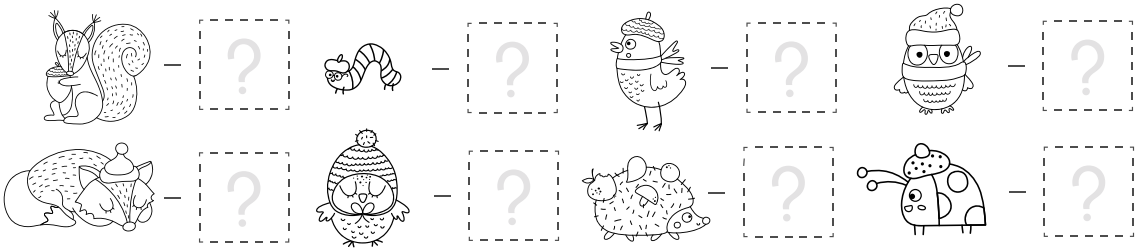

Kokius skaičius rodo pirštai?

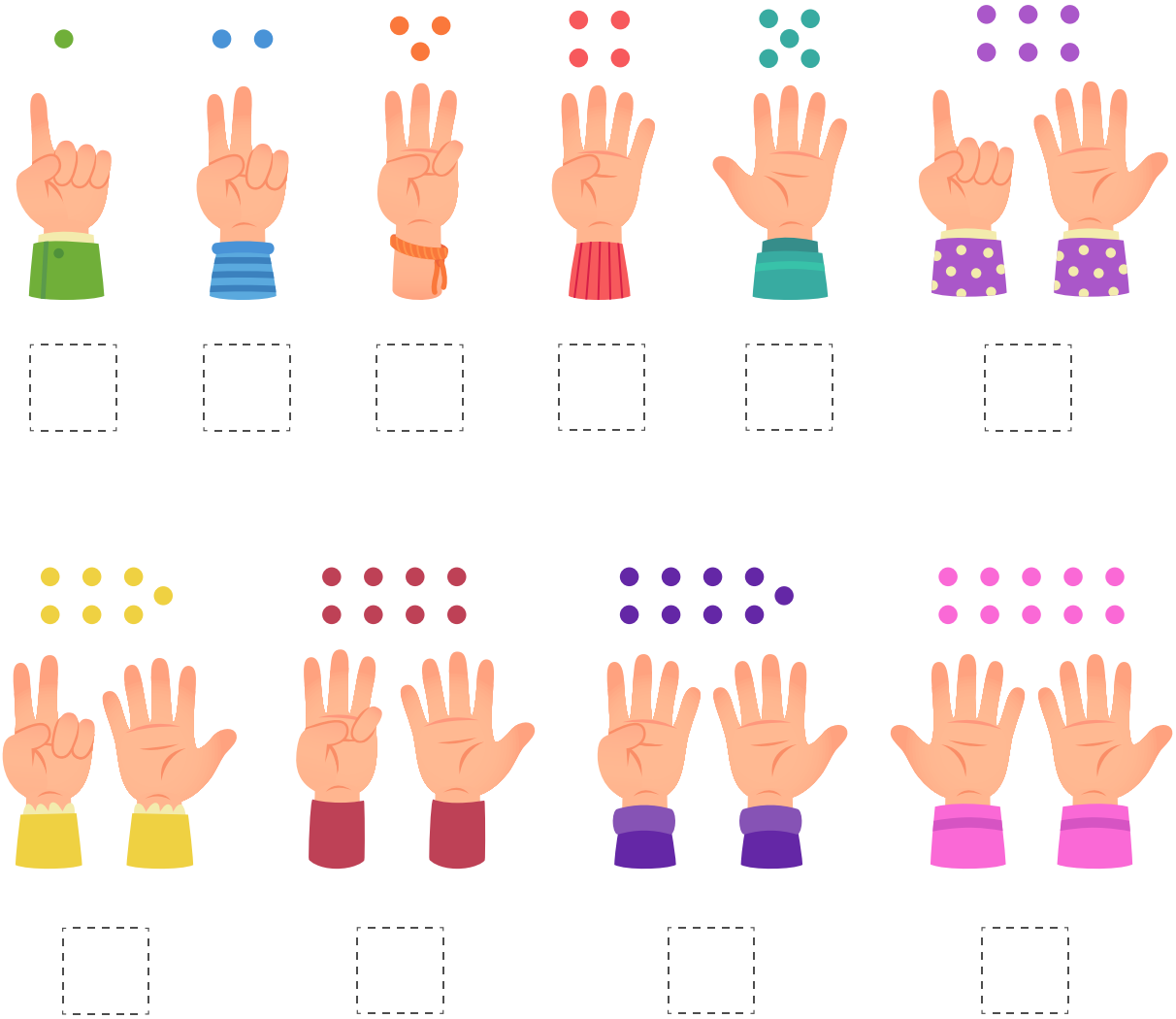

Nuspalvink skaičius

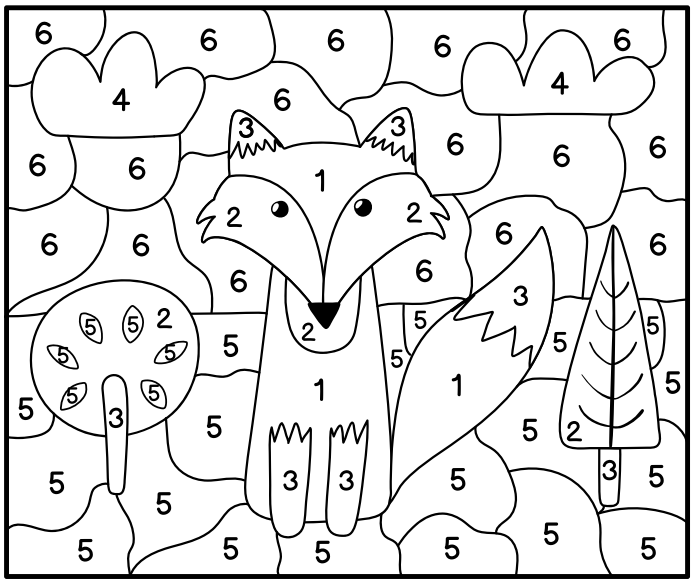

1 4
2 5
3 6

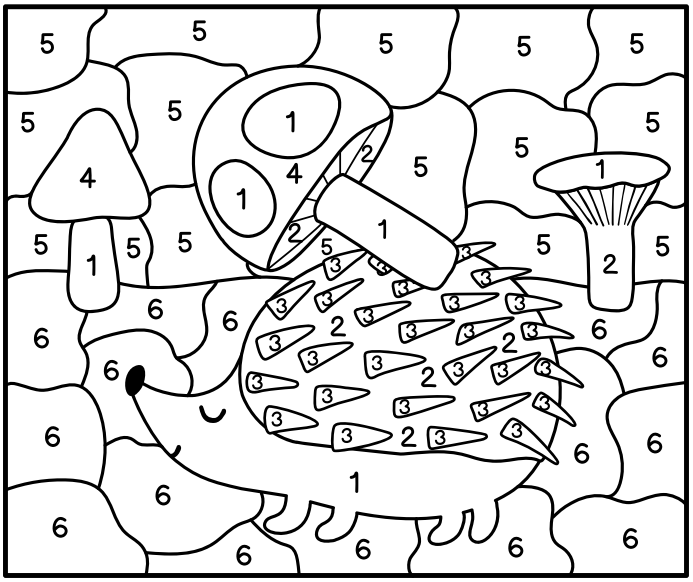

1 4
2 5
3 6

Rimi

Daugiau, mažiau arba lygu

><=

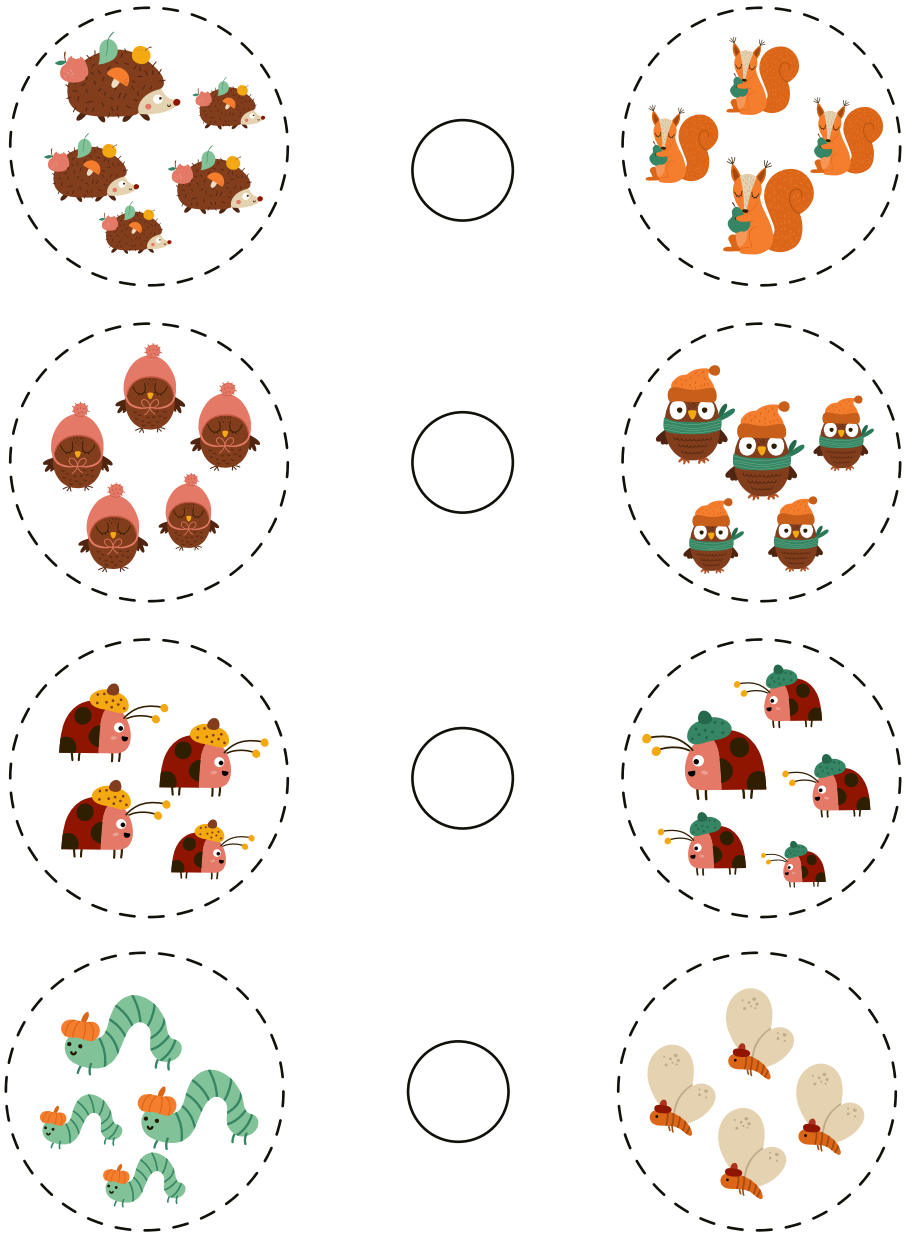

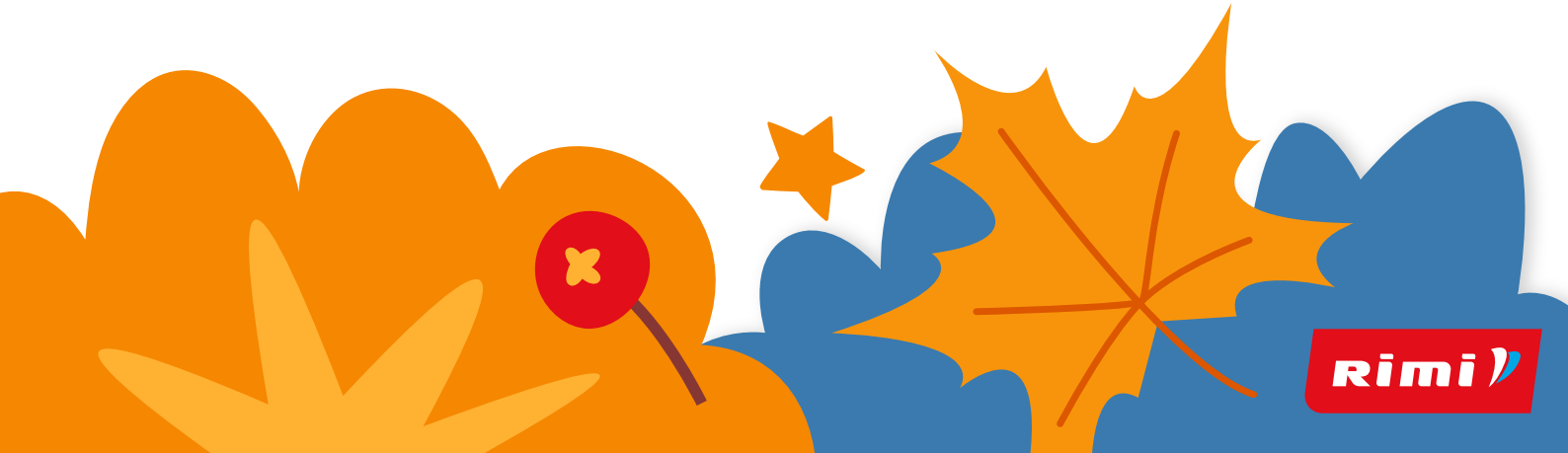

Surask 10 skirtumų

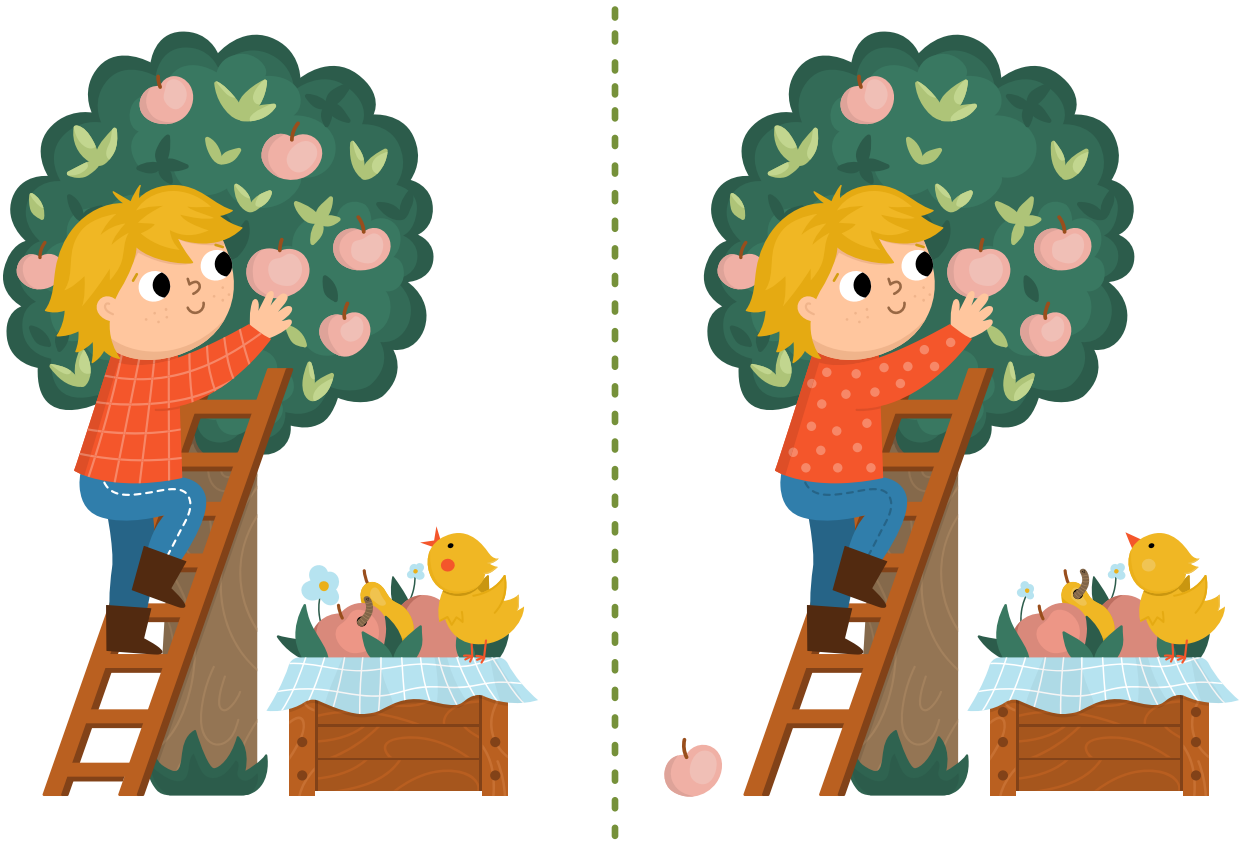

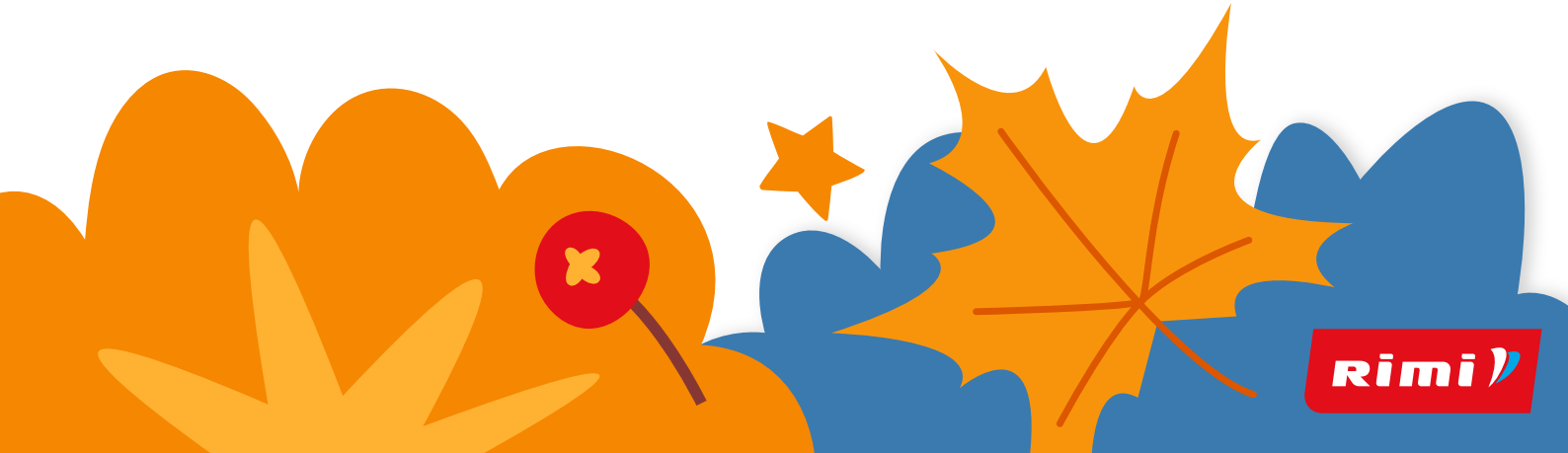

Suskaičiuok sodo gėrybes ir surask kelius pagal skaičius

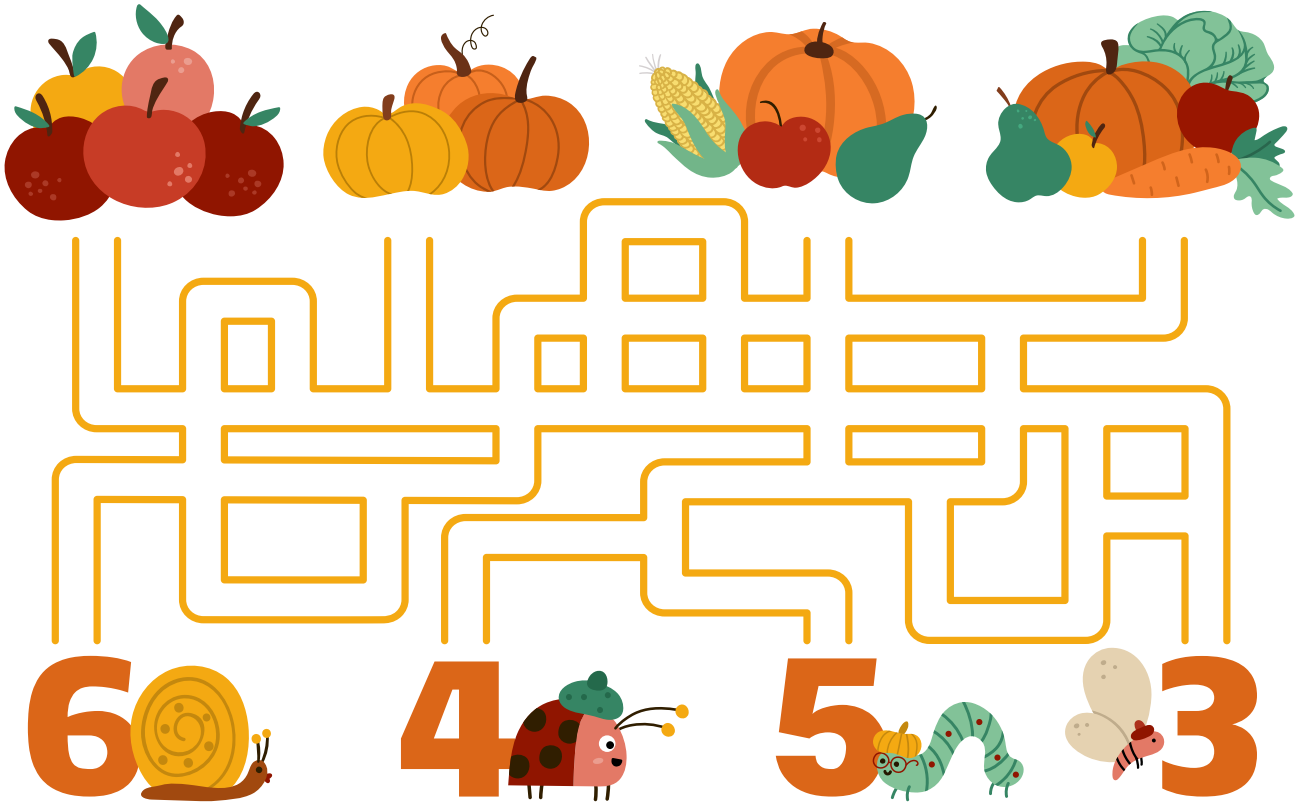

Surask 10 miške paslėptų dalykų

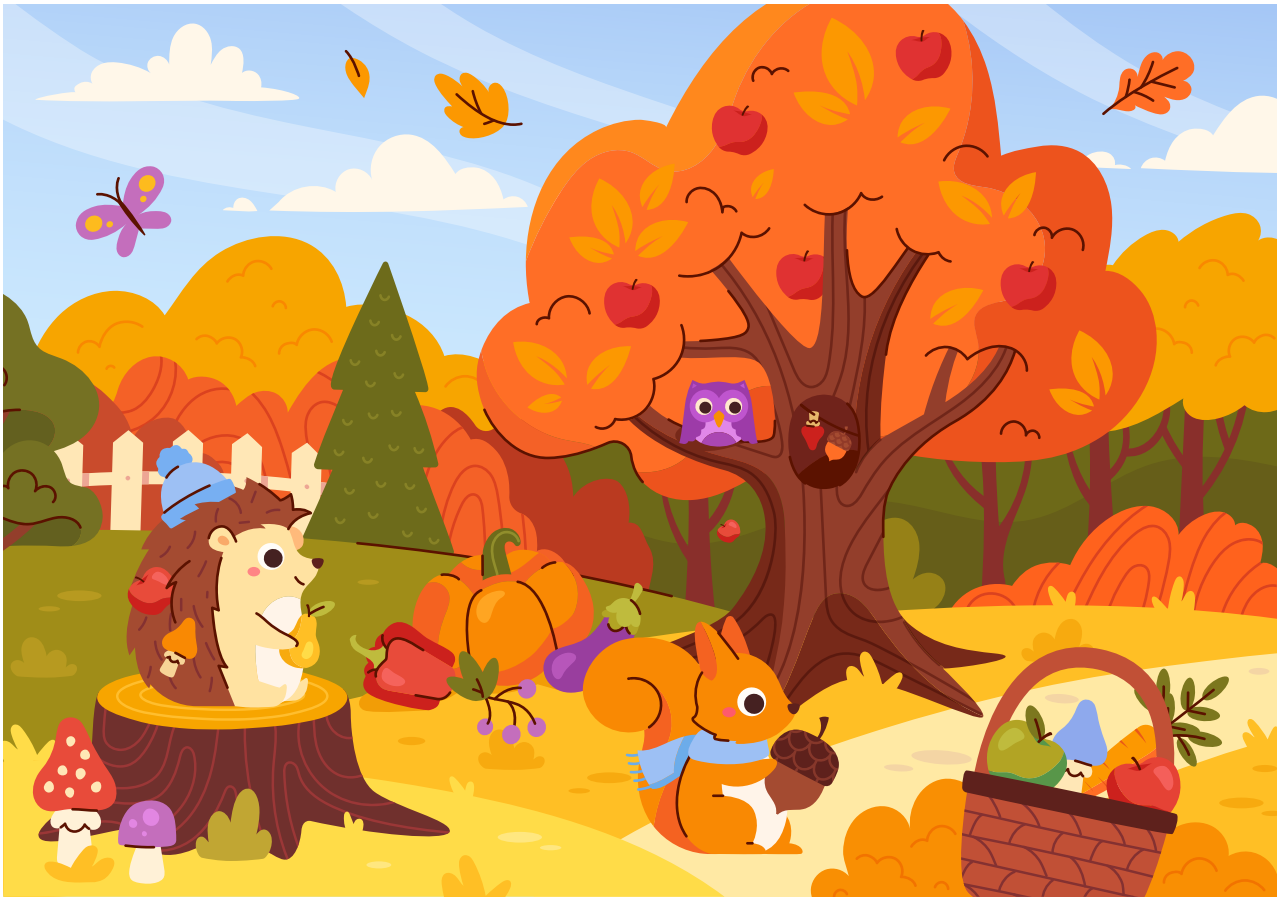

1. 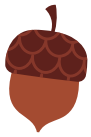
2. 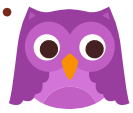
3. 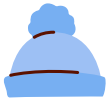
4. 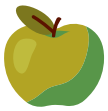
5. 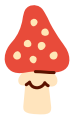
6. 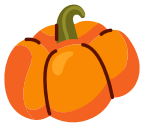
7. 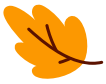
8. 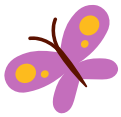
9. 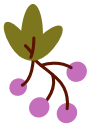
10. 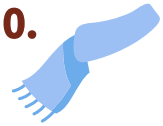

Atlik sudėties ir atimties veiksmus

7 + 3 = ☐	6 - 2 = ☐
1 + 3 = ☐	10 - 7 = ☐
6 + 3 = ☐	9 - 3 = ☐
5 + 2 = ☐	4 - 1 = ☐
4 + 6 = ☐	12 - 6 = ☐
6 + 5 = ☐	8 - 4 = ☐
8 + 4 = ☐	10 - 3 = ☐

Rimi

Kiek obuolių telpa į dėžę?

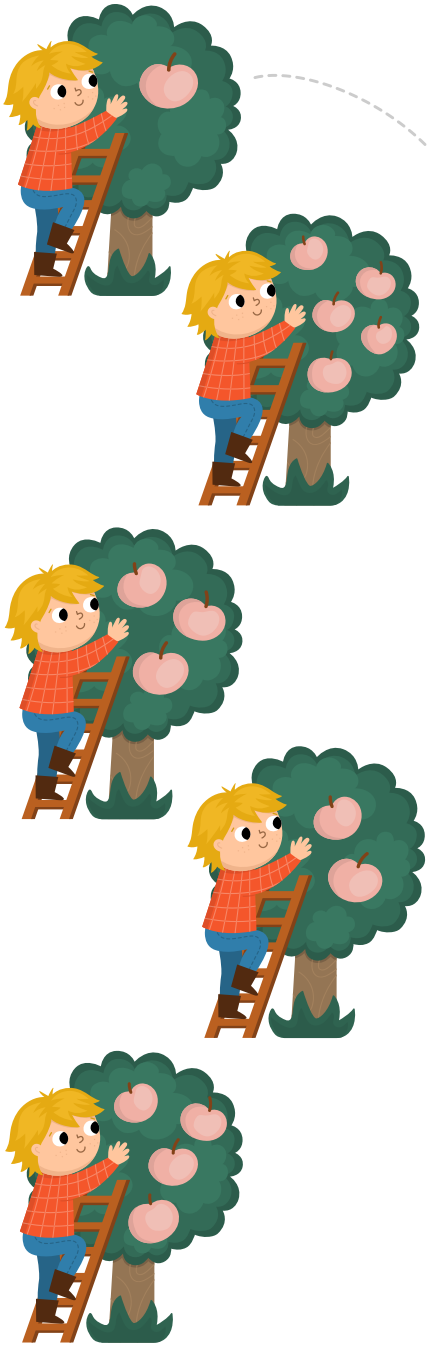

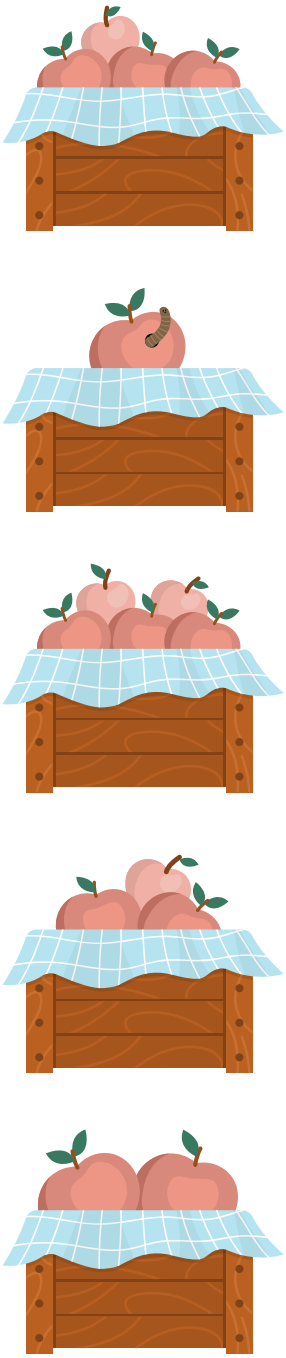

3

4

2

1

5

Nupaišyk laikrodžio rodykles

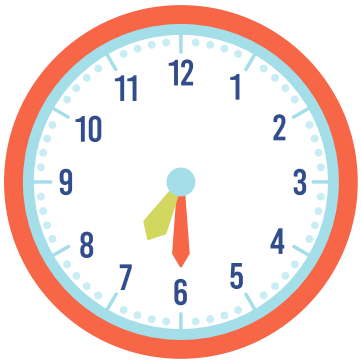

7:30

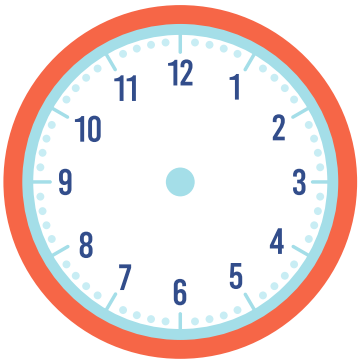

11:45

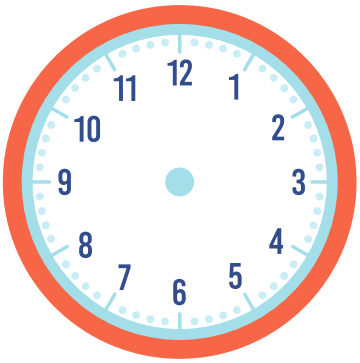

12:00

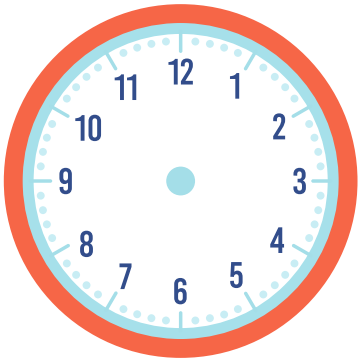

5:10

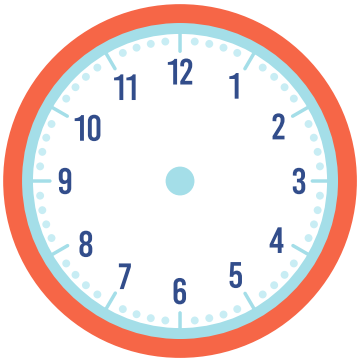

8:30

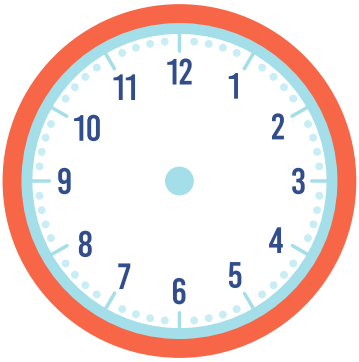

2:15

Atsakymai

5 puslapis

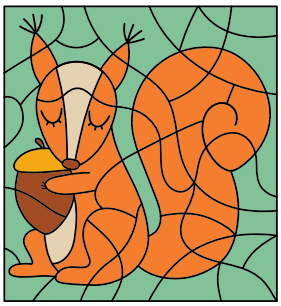

7 puslapis

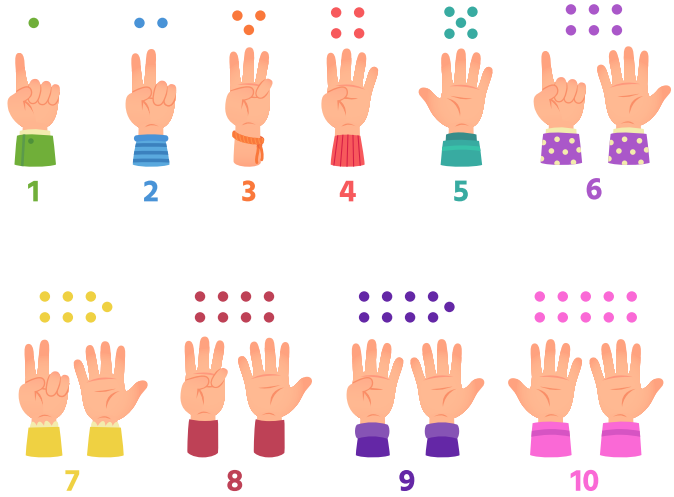

8 puslapis

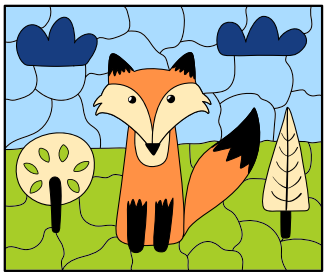

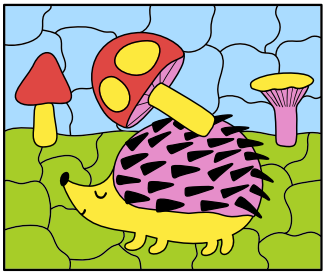

13 puslapis

7 + 3 = **10**	6 - 2 = **4**
1 + 3 = **4**	10 - 7 = **3**
6 + 3 = **9**	9 - 3 = **6**
5 + 2 = **7**	4 - 1 = **3**
4 + 6 = **10**	12 - 6 = **6**
6 + 5 = **11**	8 - 4 = **4**
8 + 4 = **12**	10 - 3 = **7**